Repeated Addition (Playing Cards)

Name: **Date:**

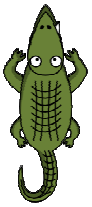

- Look at each set of pictures. Write the matching repeated addition and multiplication.

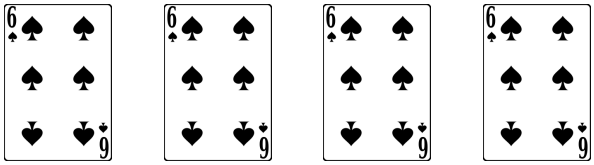

6 + 6 + 6 + 6 = 24	4 x 6 = 24

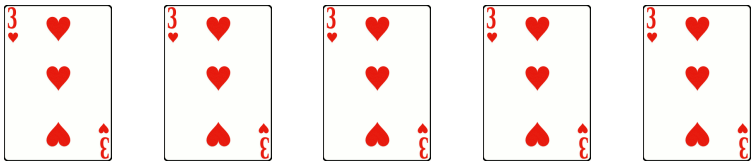

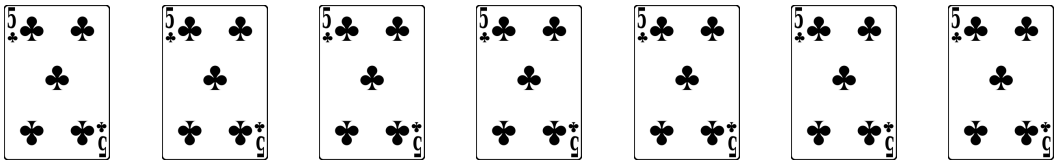

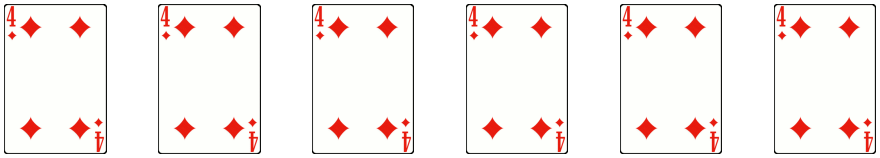

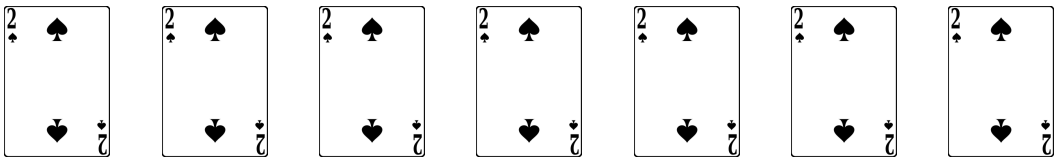

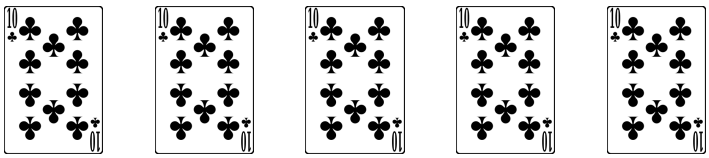

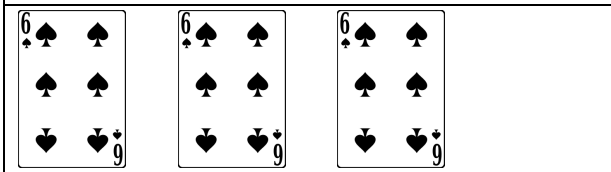

© www.snappymaths.com For non-commercial, educational use only.