Measuring to the Nearest cm (5)

Name: **Date:**

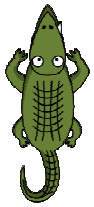

- Measure each line to the nearest cm.

	_____ cm
	_____ cm
	_____ cm
	_____ cm
	_____ cm
	_____ cm
	_____ cm
	_____ cm
	_____ cm
	_____ cm
	_____ cm
	_____ cm

© www.snappymaths.com For non-commercial, educational use only.