Measuring to the Nearest ½cm

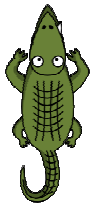

Name: **Date:**

- Measure each line to the nearest ½cm.

	_____ cm
	_____ cm
	_____ cm
	_____ cm
	_____ cm
	_____ cm
	_____ cm
	_____ cm
	_____ cm
	_____ cm
	_____ cm
	_____ cm

© www.snappymaths.com For non-commercial, educational use only.