# Measuring to the Nearest ½cm (5)

**Name:** **Date:**

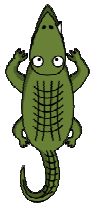

- Measure each line to the nearest ½cm.

| | |
|---|---|
| | _____ cm |
| | _____ cm |
| | _____ cm |
| | _____ cm |
| | _____ cm |
| | _____ cm |
| | _____ cm |
| | _____ cm |
| | _____ cm |
| | _____ cm |
| | _____ cm |
| | _____ cm |

© www.snappymaths.com For non-commercial, educational use only.