Half Hours – Draw the hands (words) 2

Name: **Date:**

- Draw the missing hands on each clock.

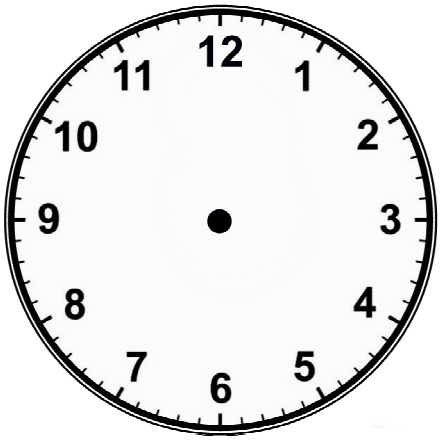	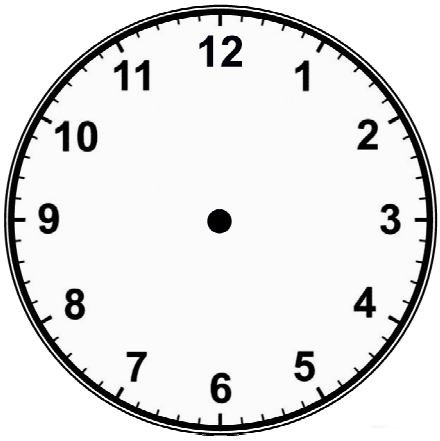	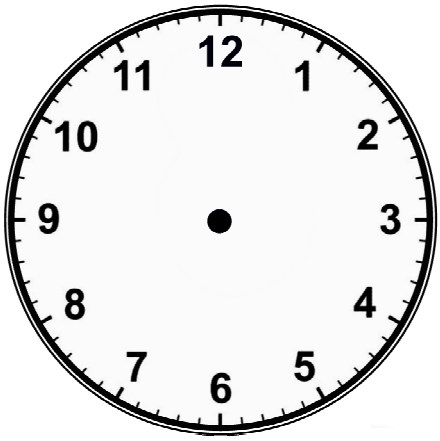
3 o'clock	half past 3	half past 5
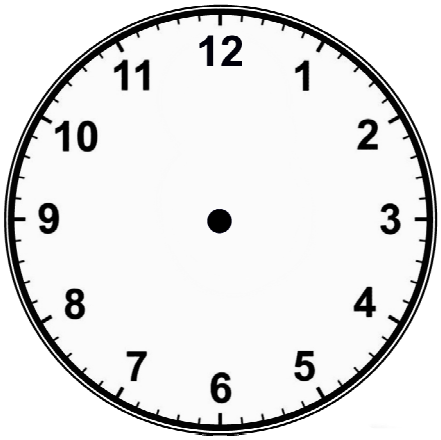	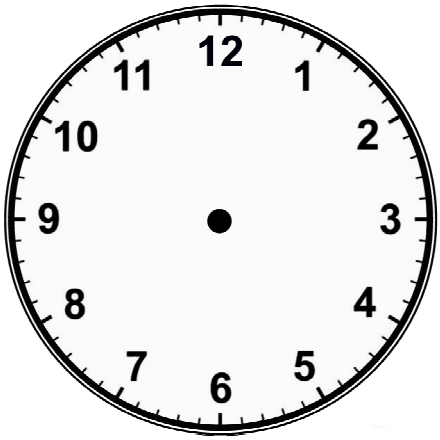	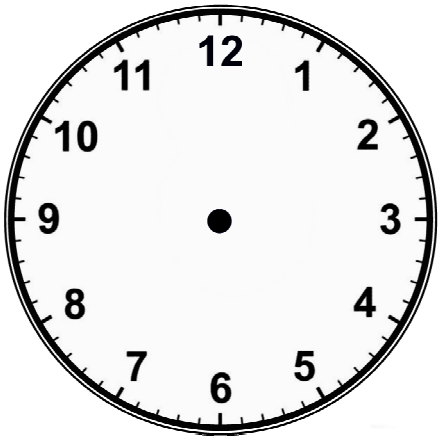
1 o'clock	half past 12	2 o'clock
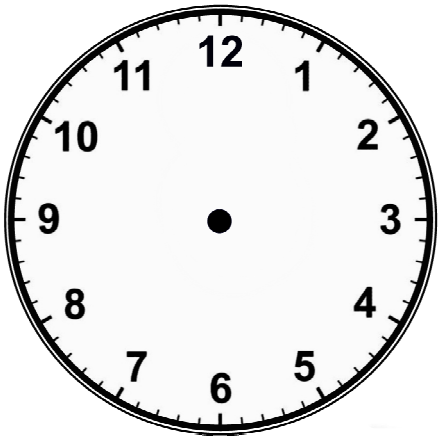	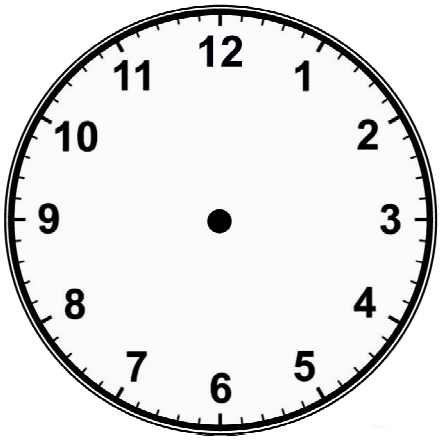	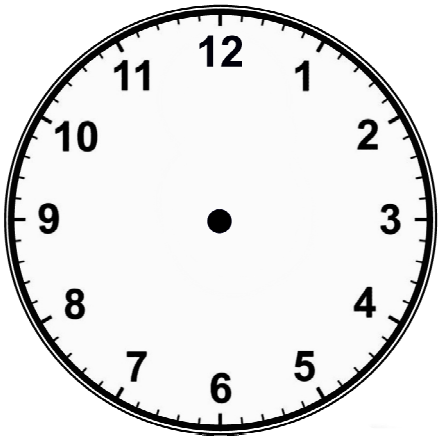
half past 8	half past 6	half past 9

© www.snappymaths.com For non-commercial, educational use only.