Half Hours – Draw the hands (words) 3

Name: **Date:**

- Draw the missing hands on each clock.

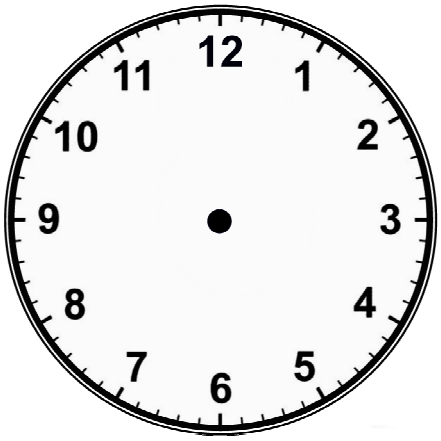	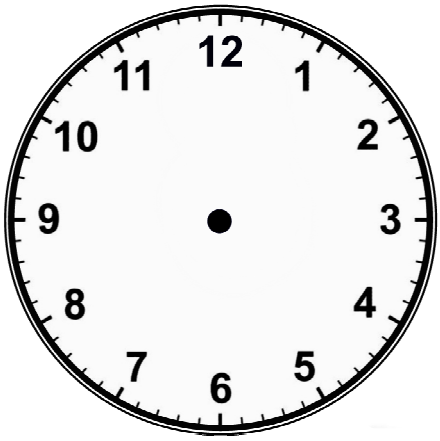	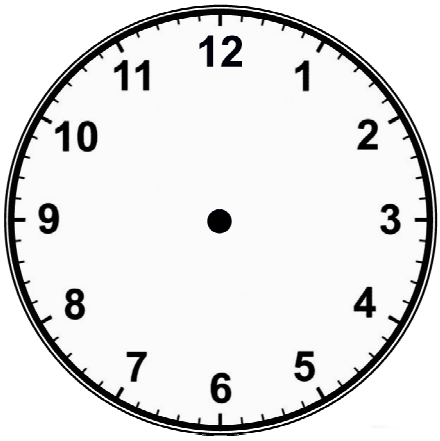
half past 10	6 o'clock	half past 6
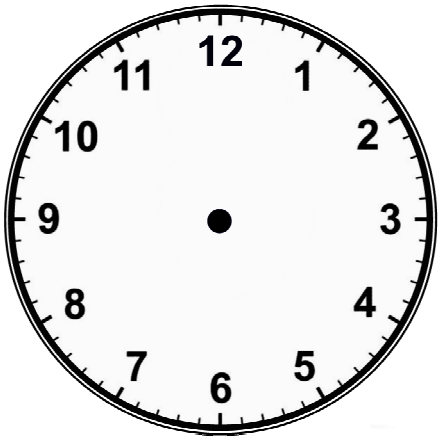	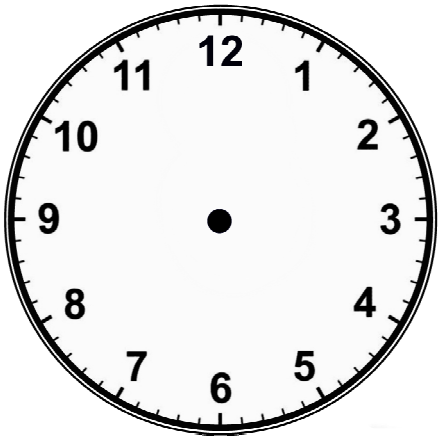	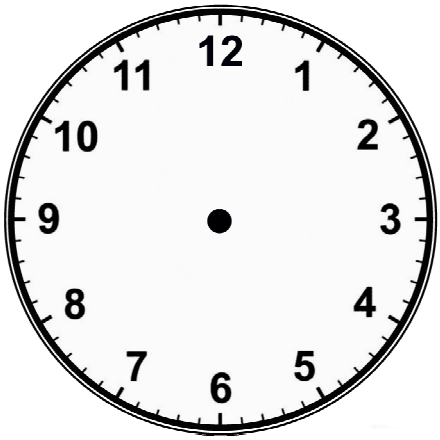
half past 2	half past 5	11 o'clock
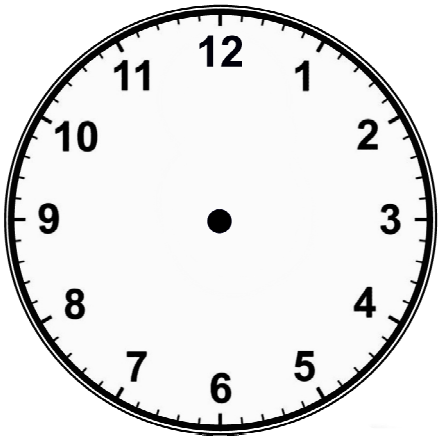	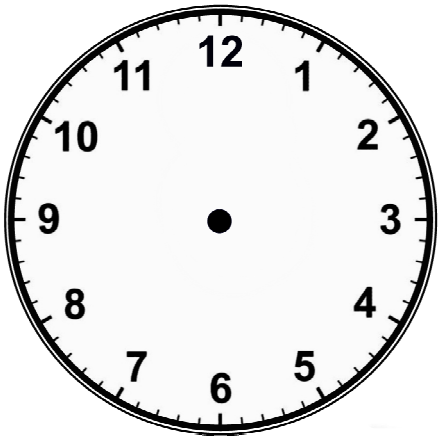	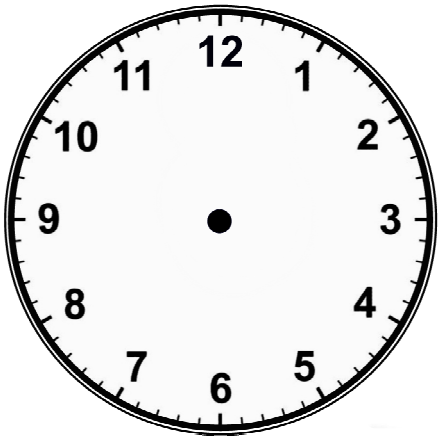
7 o'clock	half past 1	half past 3

© www.snappymaths.com For non-commercial, educational use only.