Half Hours – Draw the hands (words) 4

Name: **Date:**

- Draw the missing hands on each clock.

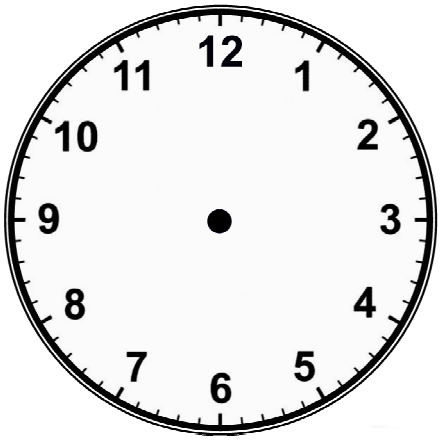	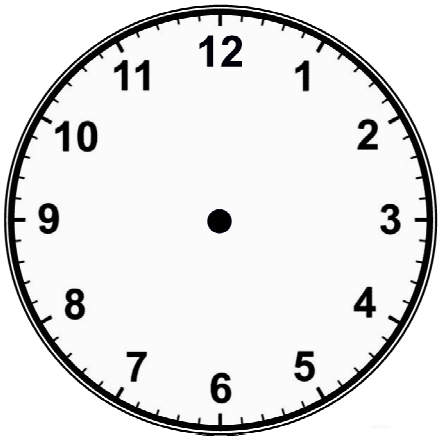	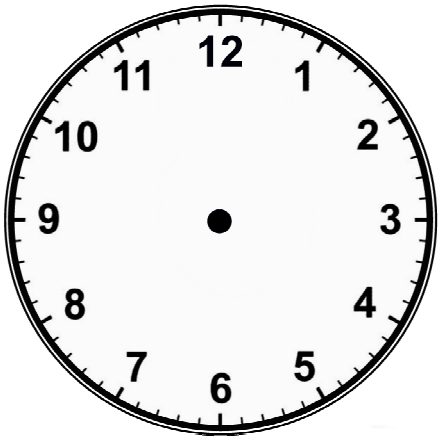
7 o'clock	half past 9	half past 1
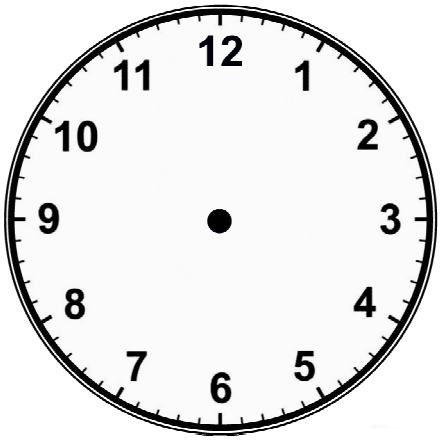	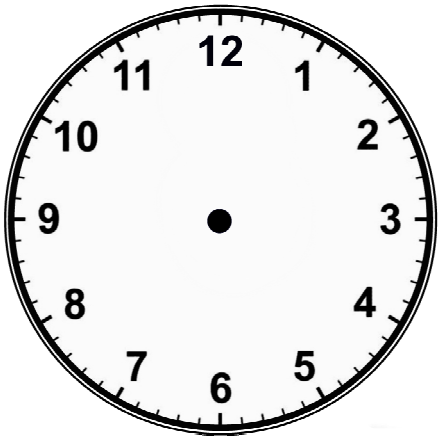	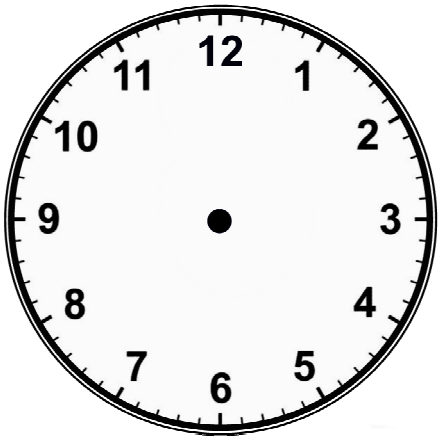
half past 10	4 o'clock	half past 5
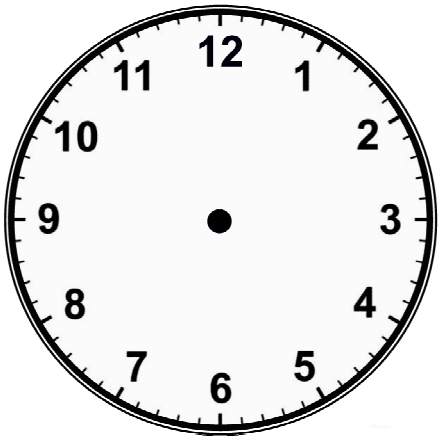	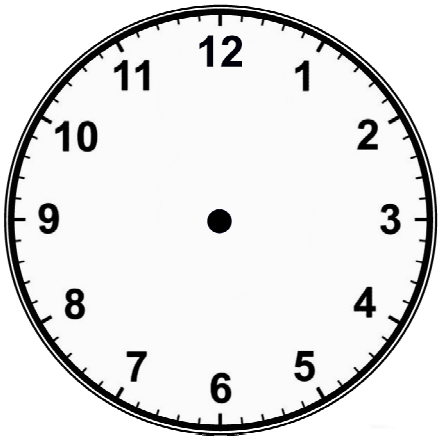	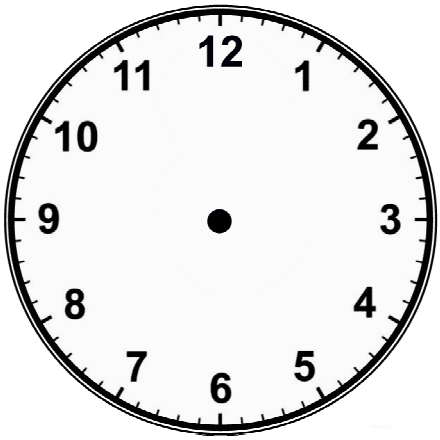
half past 7	12 o'clock	half past 12

© www.snappymaths.com For non-commercial, educational use only.