Half Hours – Draw the hands (words) 5

Name: **Date:**

- Draw the missing hands on each clock.

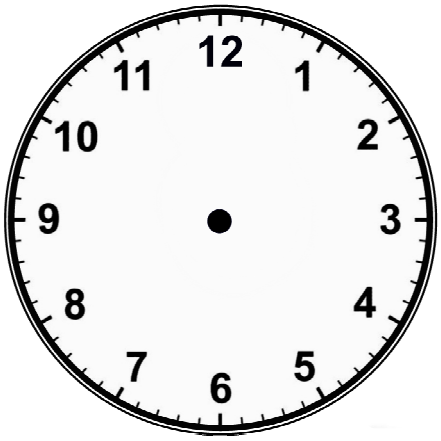	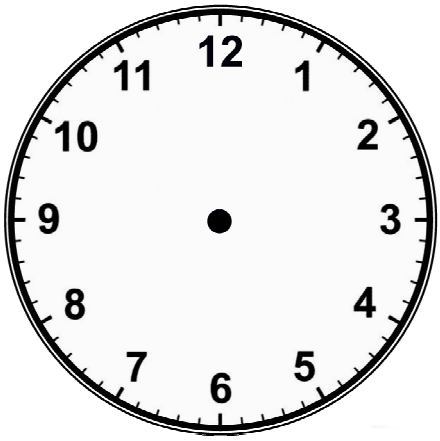	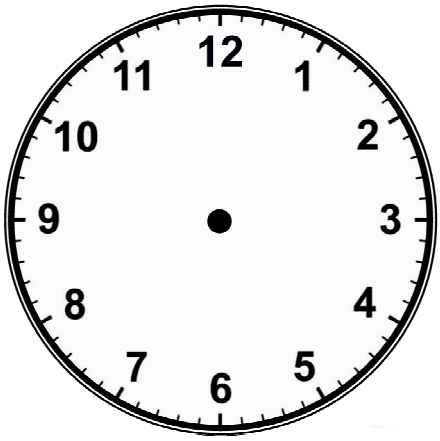
half past 10	9 o'clock	half past 3
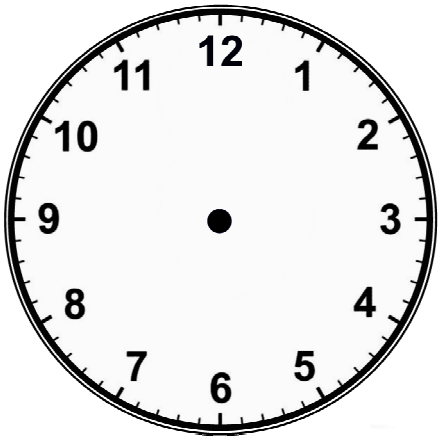	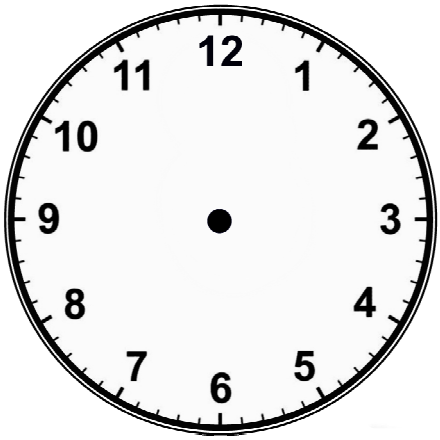	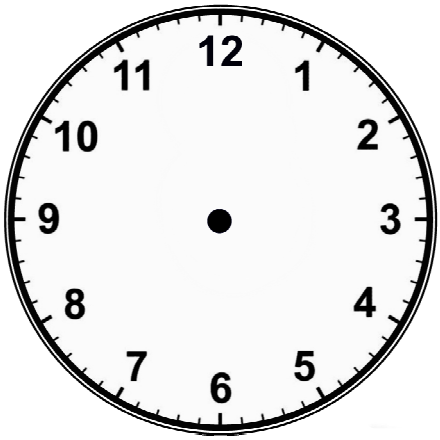
5 o'clock	half past 8	12 o'clock
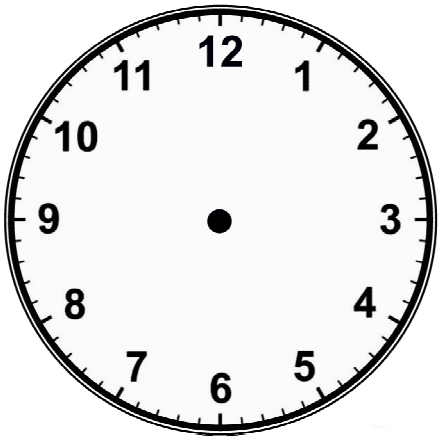	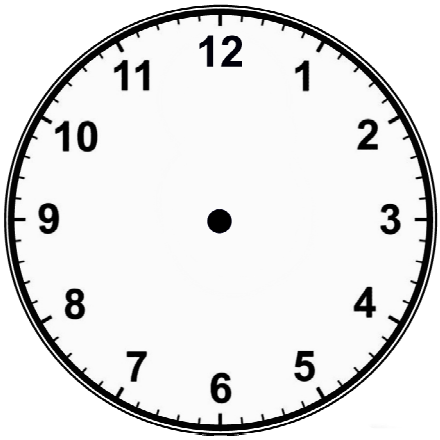	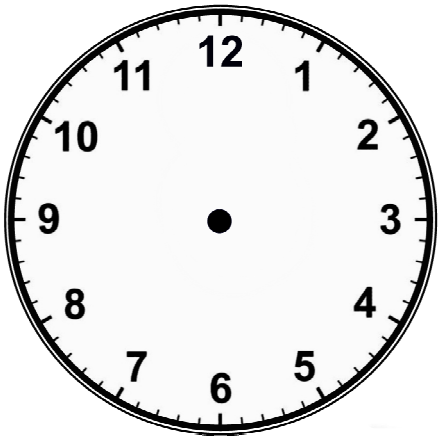
half past 6	half past 11	half past 4

© www.snappymaths.com For non-commercial, educational use only.