Half Hours – Draw the hands (24-hour digital) 4

Name: **Date:**

- Draw the missing hands on each clock.

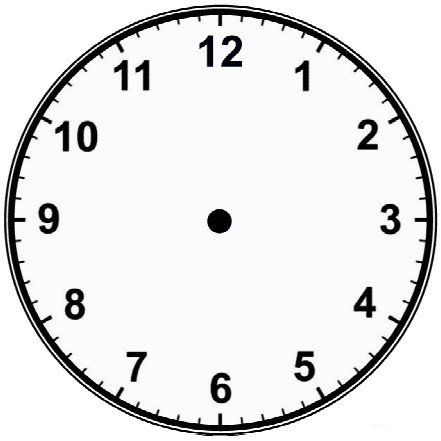	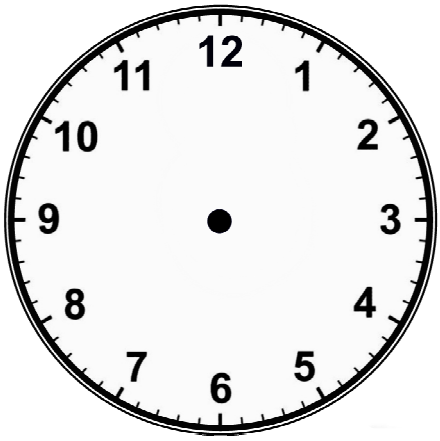	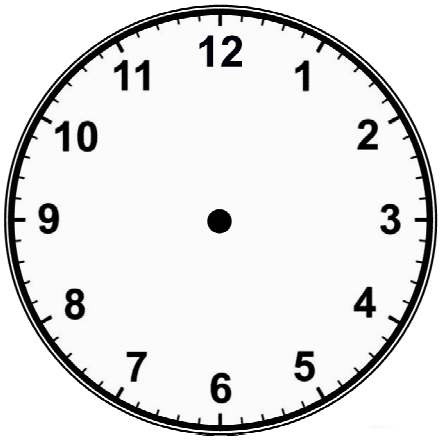
22:30	23:00	14:00
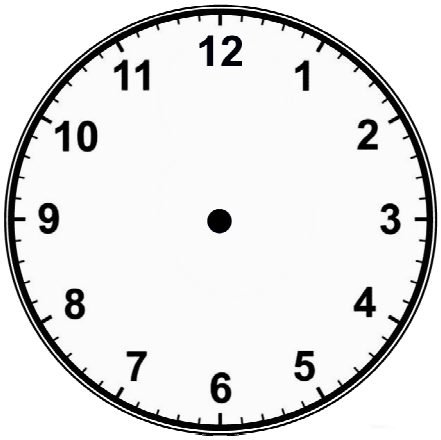	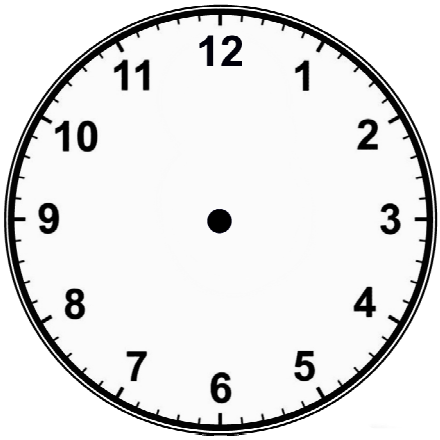	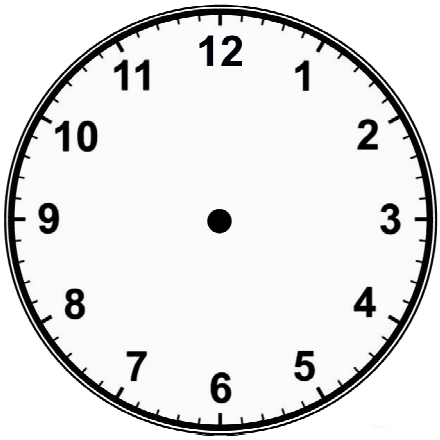
13:30	16:30	19:30
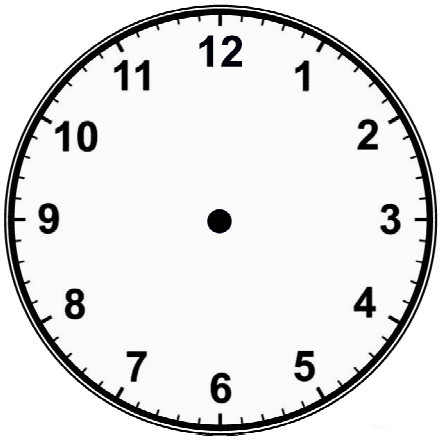	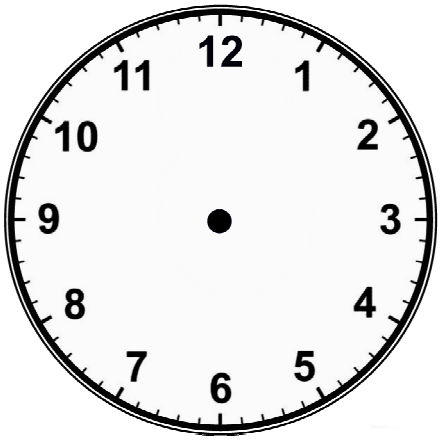	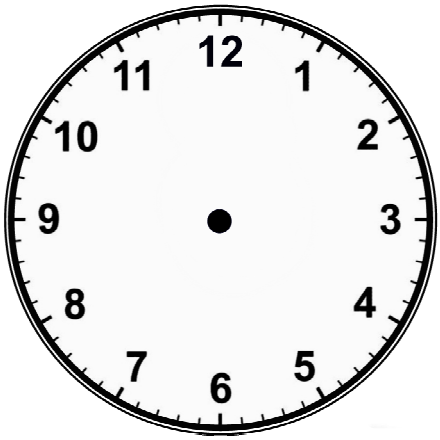
15:00	17:30	21:30

© www.snappymaths.com For non-commercial, educational use only.