Half Hours – Draw the hands (24-hour digital) 5

Name: **Date:**

- Draw the missing hands on each clock.

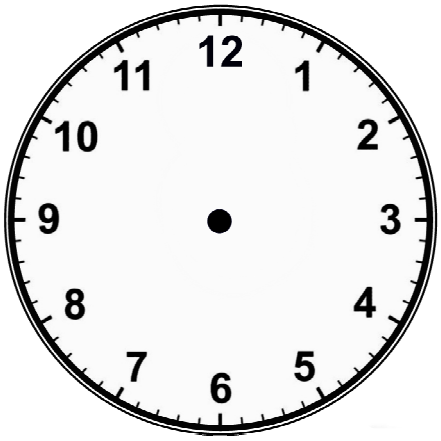	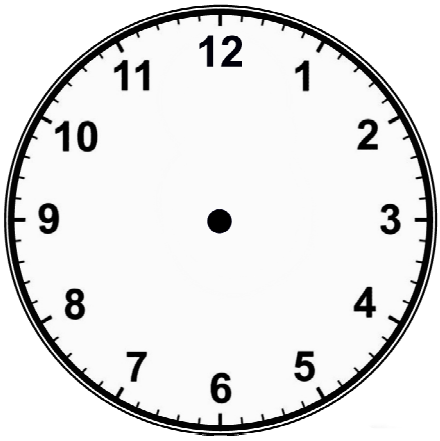	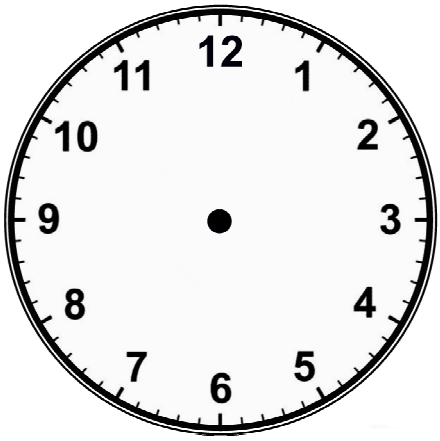
00:30	22:00	15:30
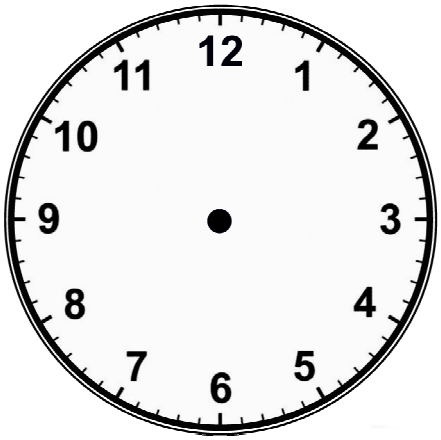	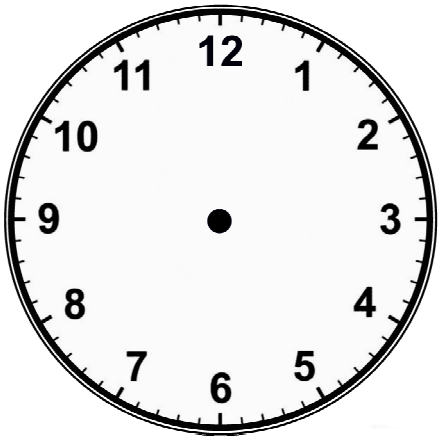	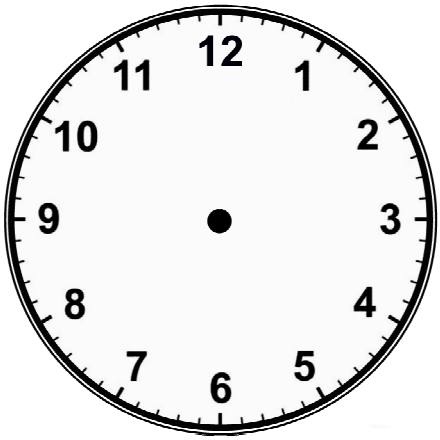
13:30	19:00	21:30
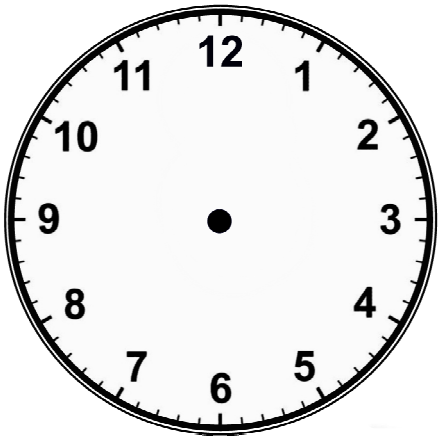	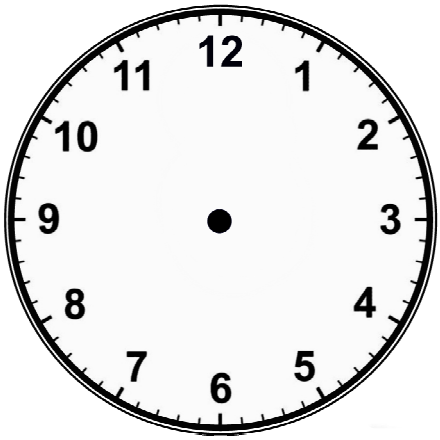	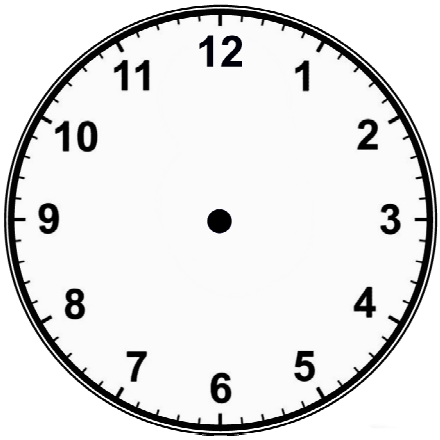
23:30	18:00	20:30

© www.snappymaths.com For non-commercial, educational use only.