Name: Date:

Reading the Time (Roman Numerals) S1

♦ Write the time shown on each clock...

1.

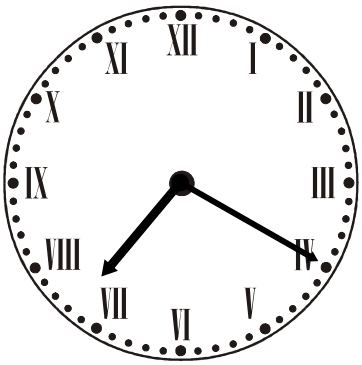

2.

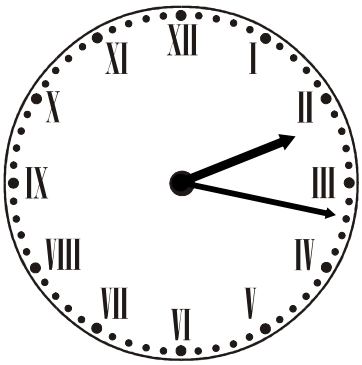

3.

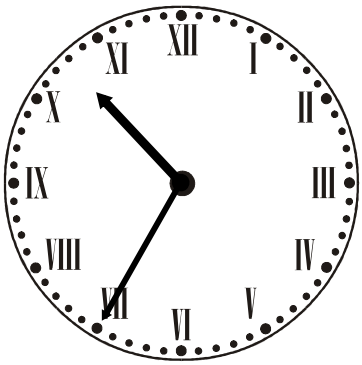

4.

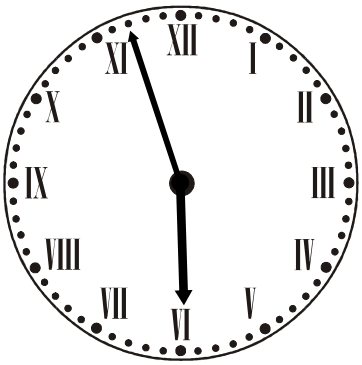

5.

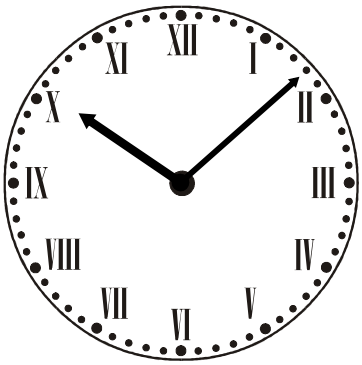

6.

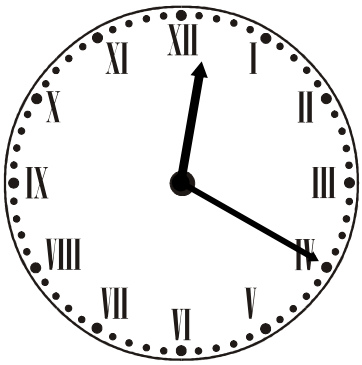

7.

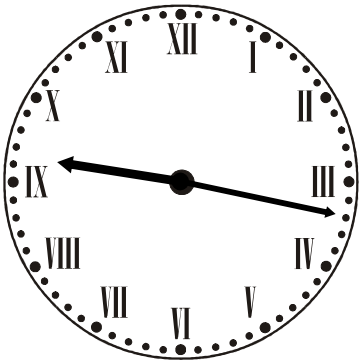

8.

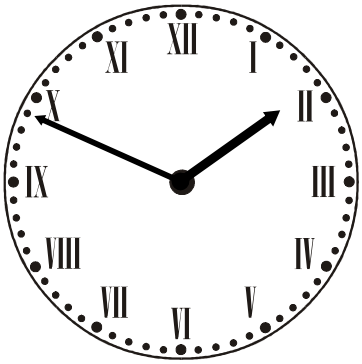

9.

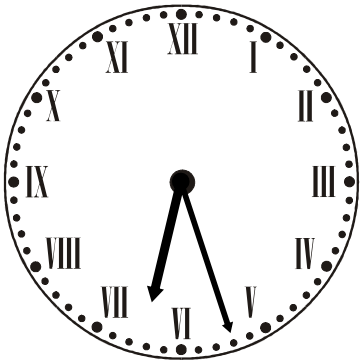

10.

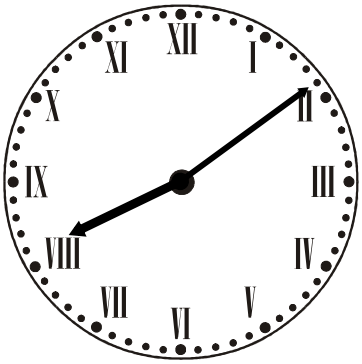

11.

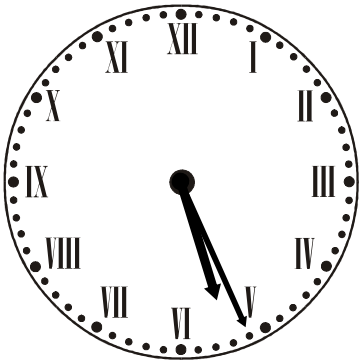

12.

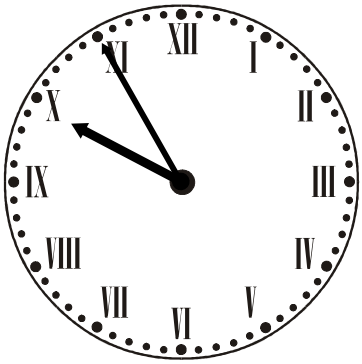

© www.snappymaths.com For non-commercial, educational use only.