Name: Date:

O'clock - Digital Time (4)

♦ Write the time shown on each clock in digital format.

1. 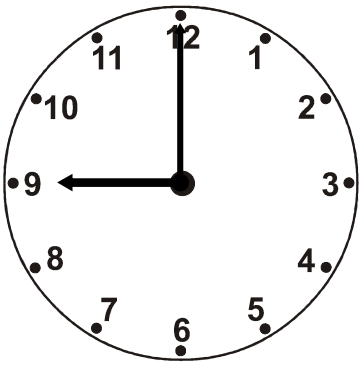

2. 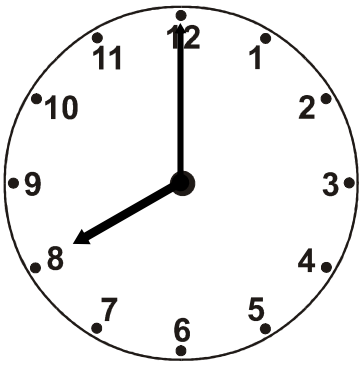

3. 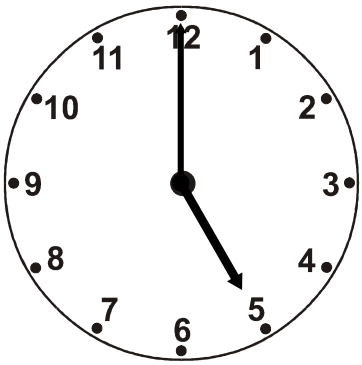

4. 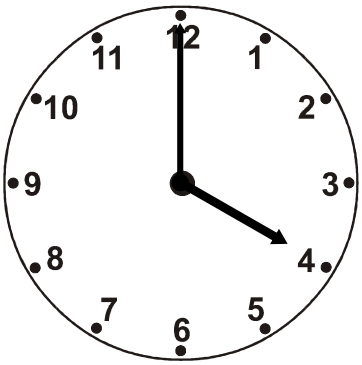

5. 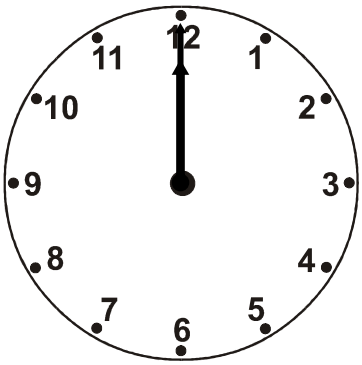

6. 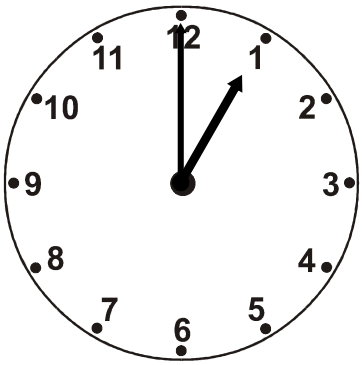

7. 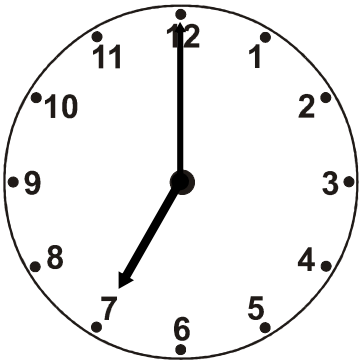

8. 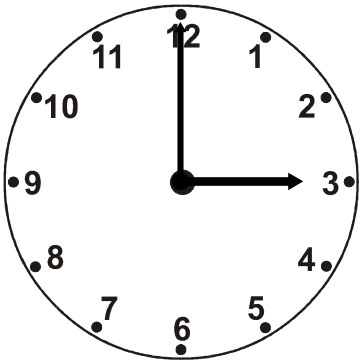

9. 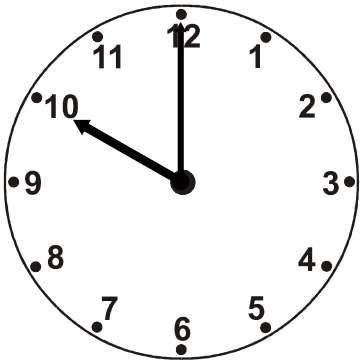

10. 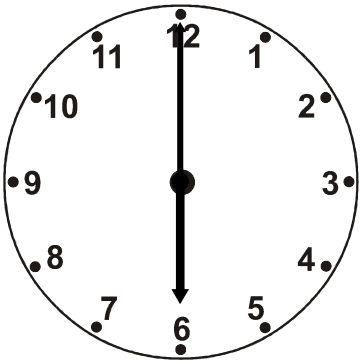

11. 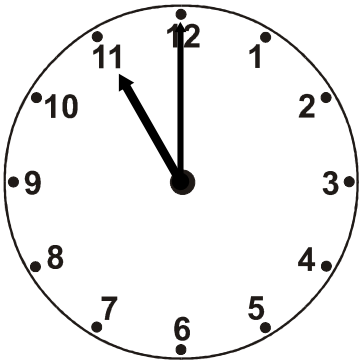

12. 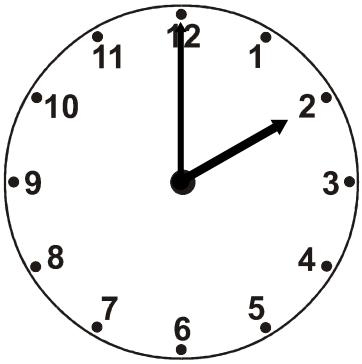

© www.snappymaths.com For non-commercial, educational use only.