# O’clock – Draw the hands (12-hour digital) 2

**Name:** **Date:**

- Draw the missing hands on each clock.

| | | |
|---|---|---|
| 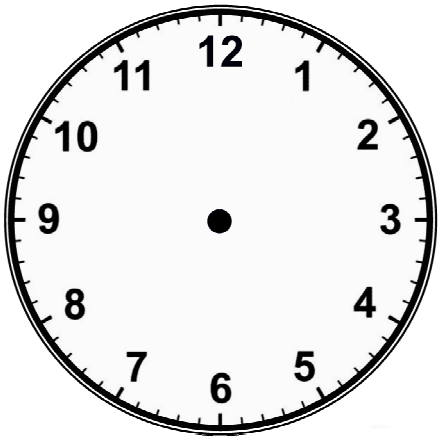 | 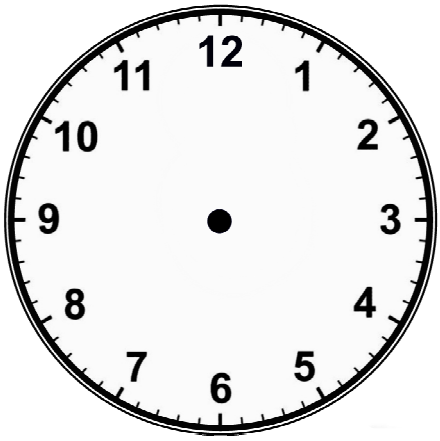 | 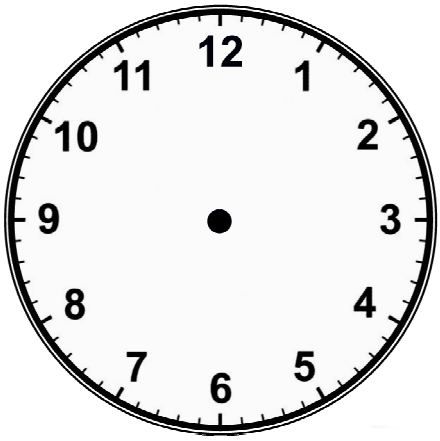 |
| 3:00 | 2:00 | 4:00 |
| 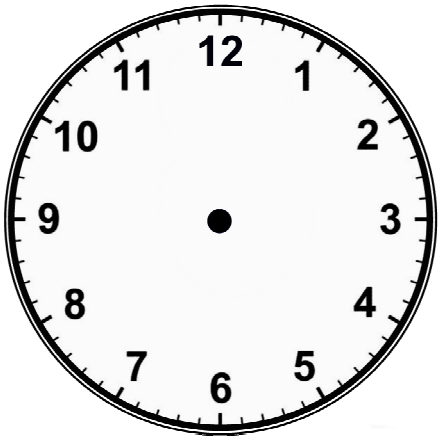 | 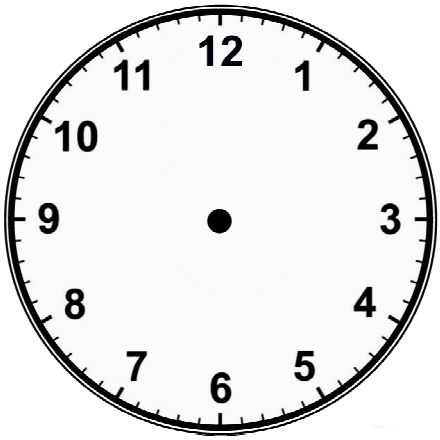 | 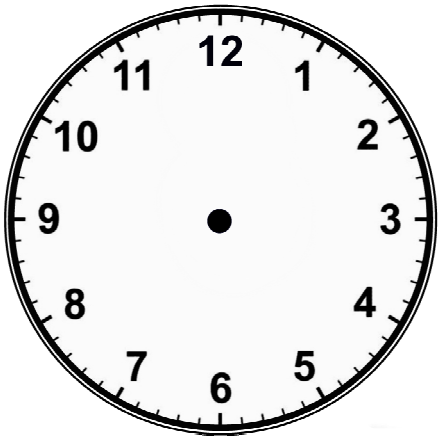 |
| 8:00 | 7:00 | 12:00 |
| 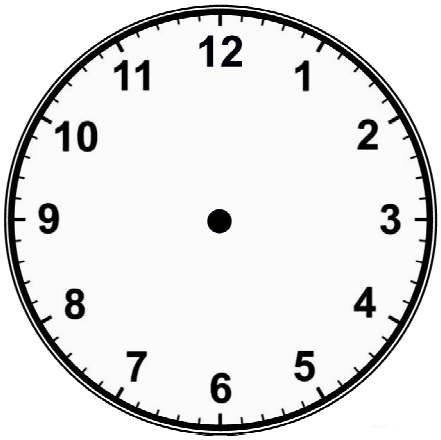 | 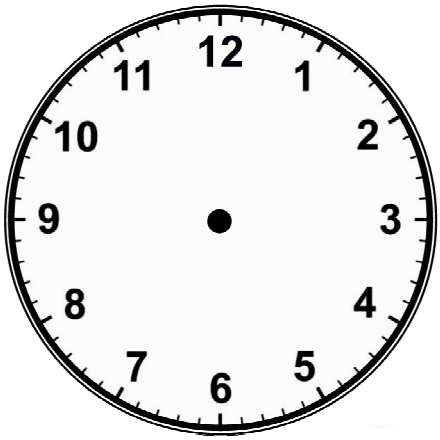 | 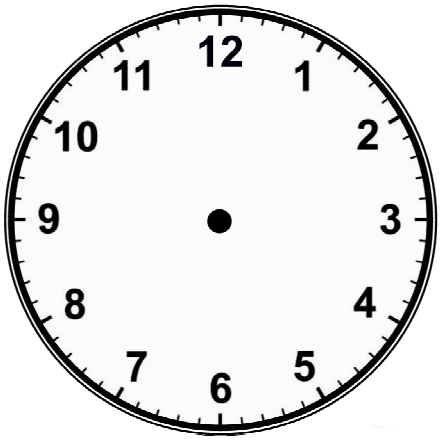 |
| 9:00 | 5:00 | 6:00 |

© www.snappymaths.com For non-commercial, educational use only.