O’clock – Draw the hands (12-hour digital) 3

Name: **Date:**

- Draw the missing hands on each clock.

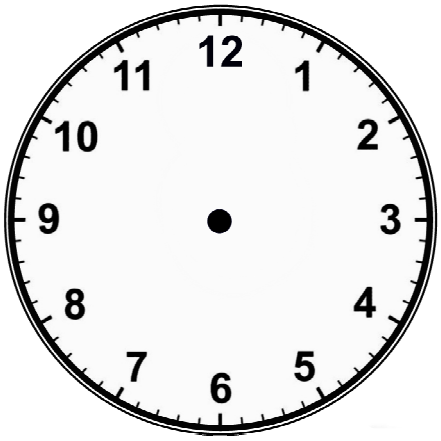	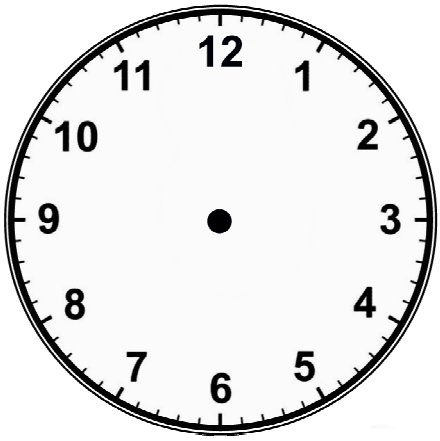	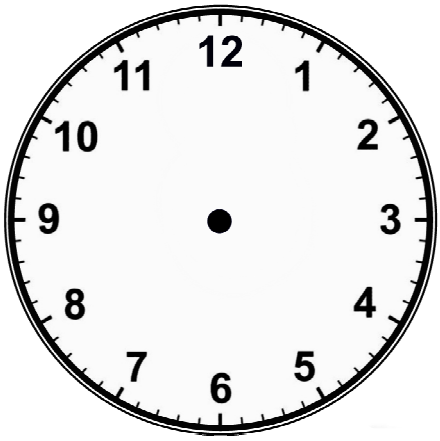
2:00	9:00	4:00
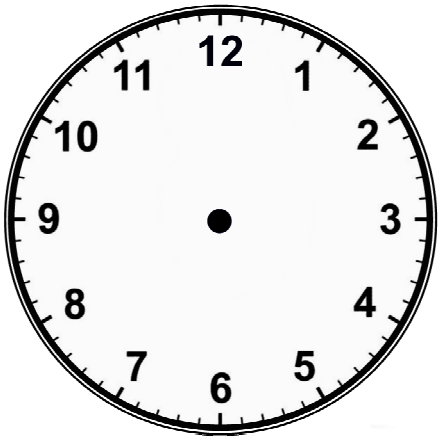	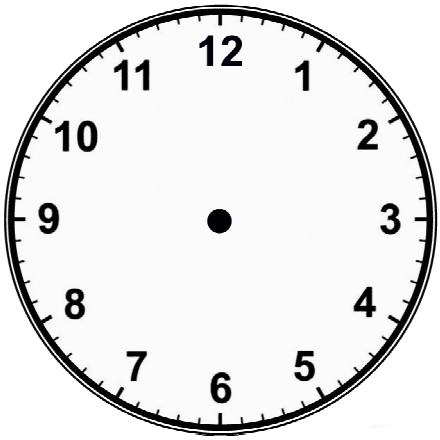	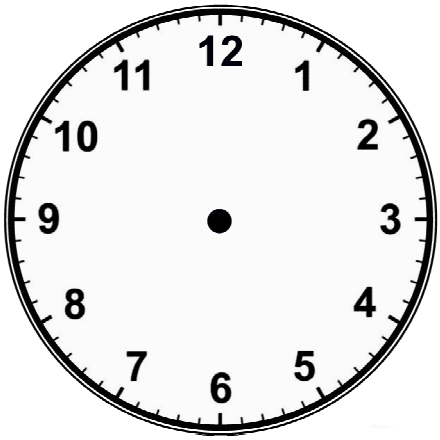
12:00	11:00	3:00
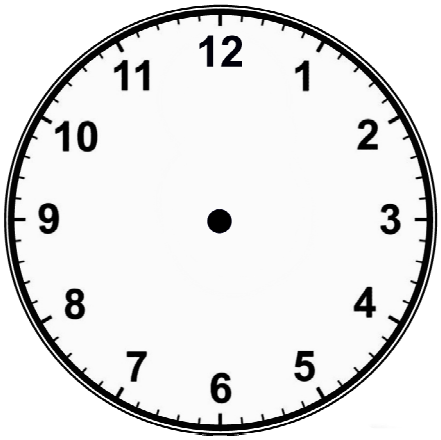	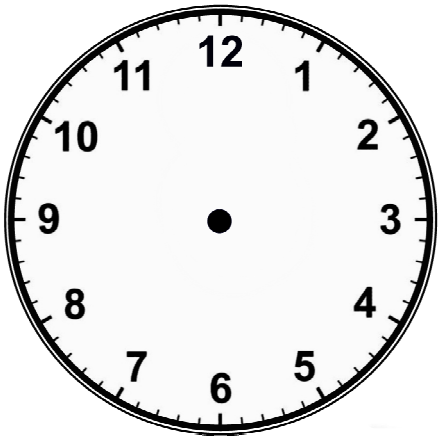	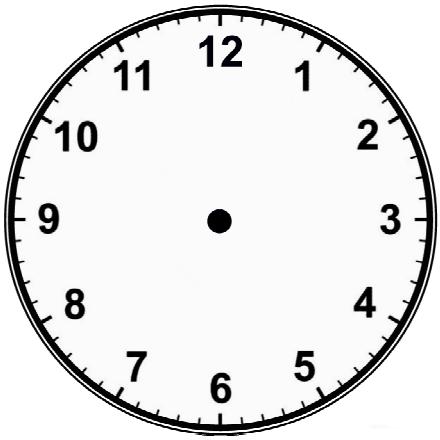
1:00	10:00	5:00

© www.snappymaths.com For non-commercial, educational use only.