O’clock – Draw the hands (12-hour digital) 4

Name: **Date:**

- Draw the missing hands on each clock.

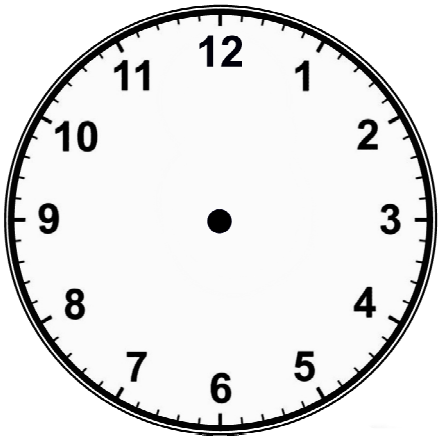	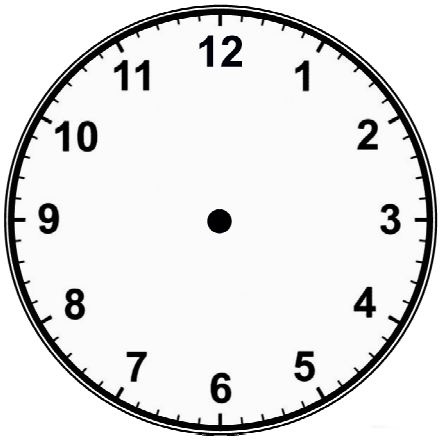	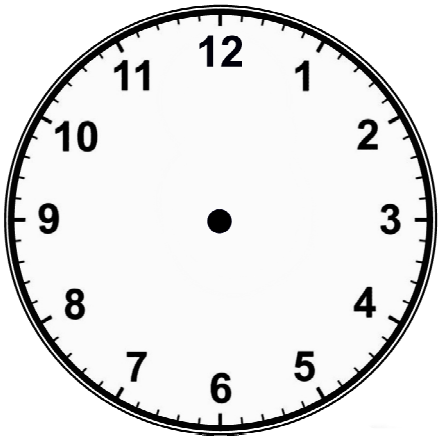
12:00	6:00	4:00
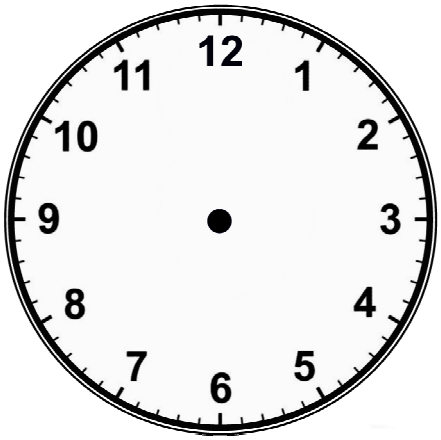	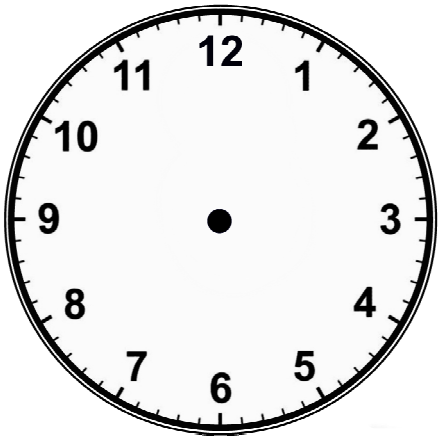	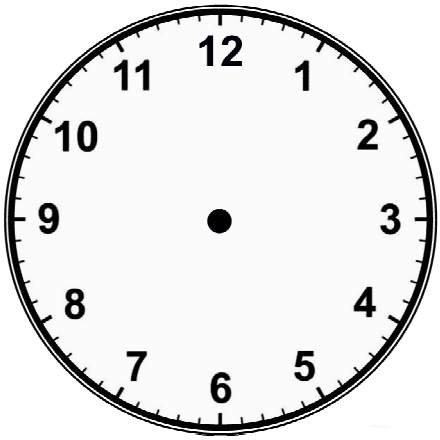
2:00	1:00	3:00
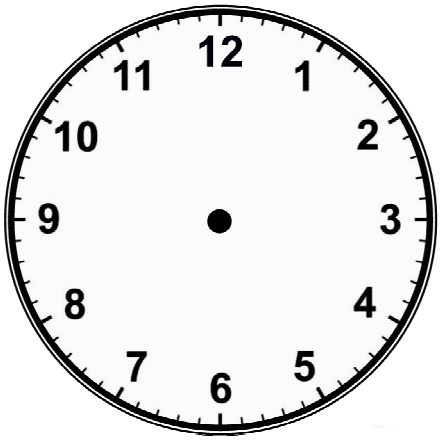	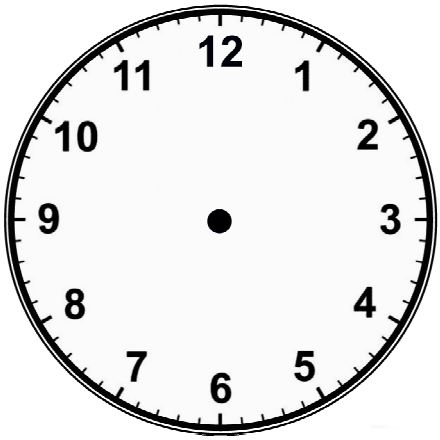	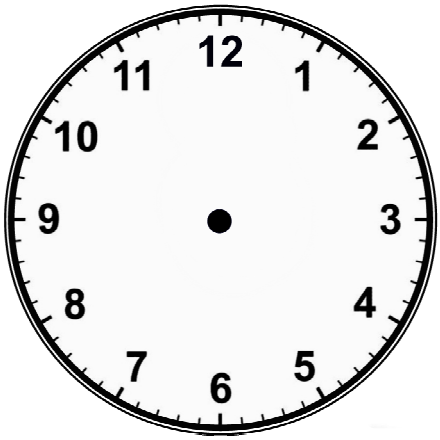
11:00	9:00	10:00

© www.snappymaths.com For non-commercial, educational use only.