O’clock – Draw the hands (12-hour digital) 5

Name: **Date:**

- Draw the missing hands on each clock.

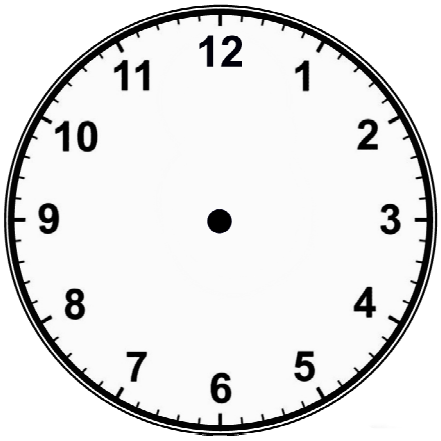	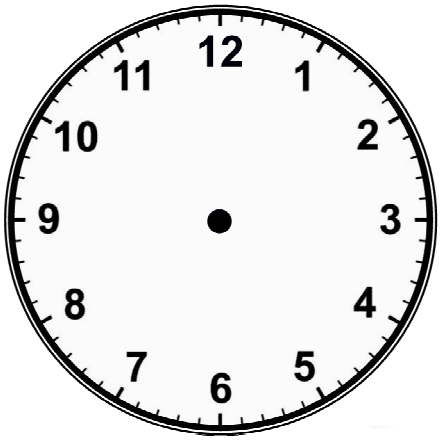	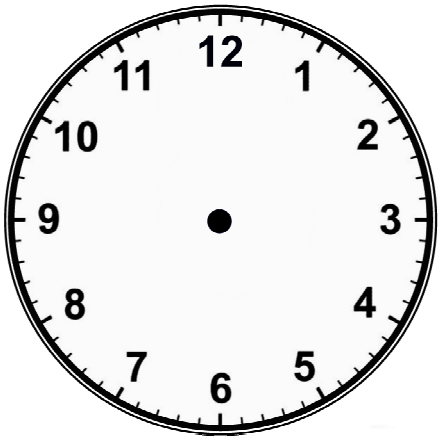
10:00	12:00	5:00
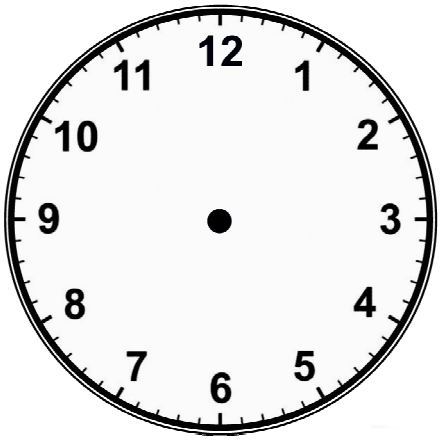	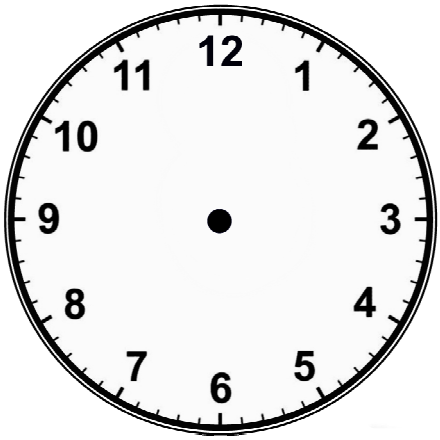	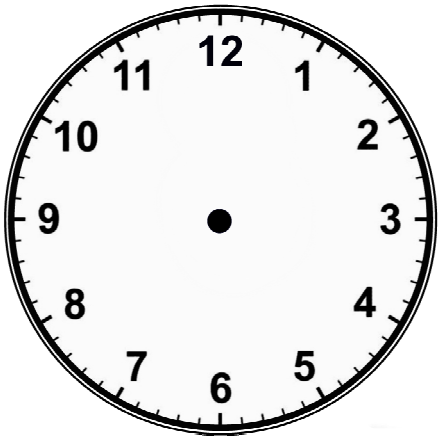
8:00	7:00	6:00
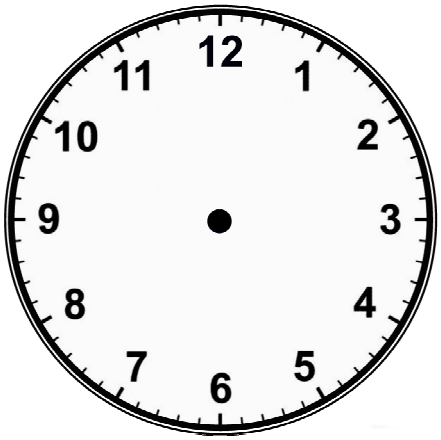	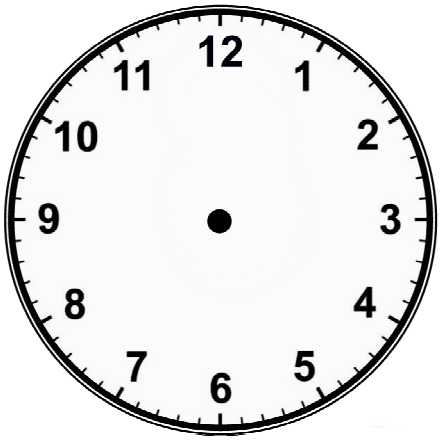	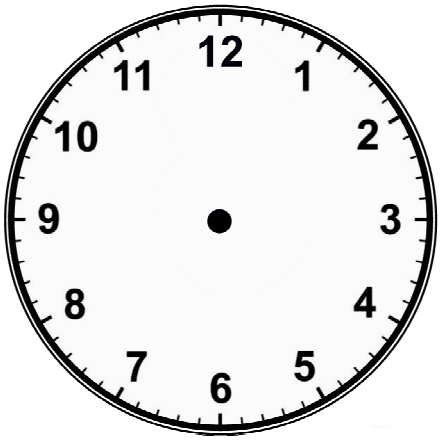
4:00	11:00	9:00

© www.snappymaths.com For non-commercial, educational use only.