O’clock – Draw the hands (24-hour digital) 3

Name: **Date:**

- Draw the missing hands on each clock.

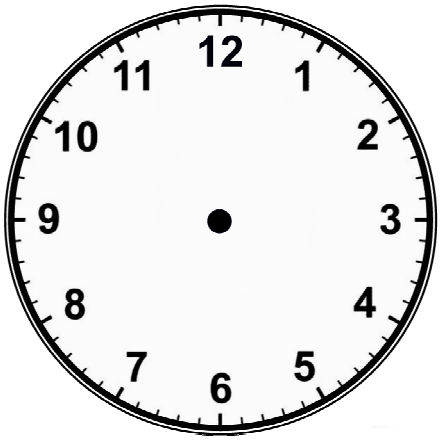	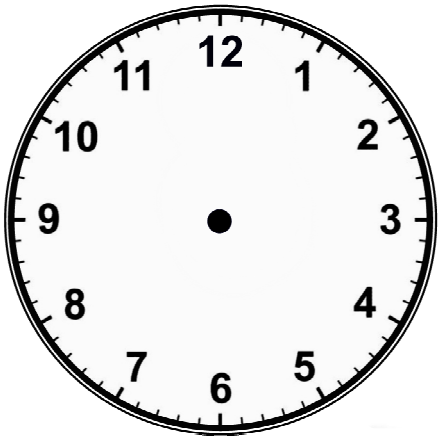	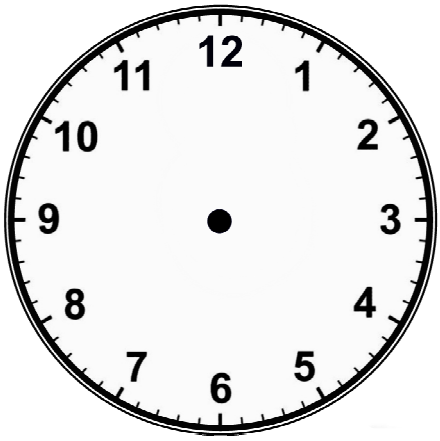
19:00	17:00	20:00
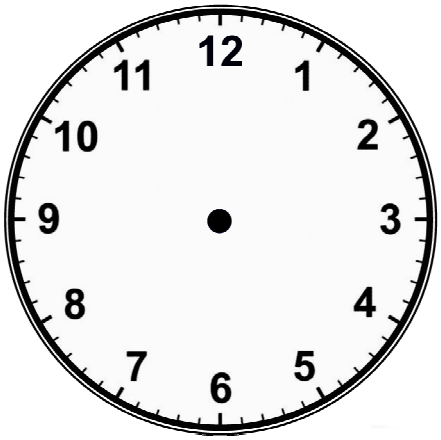	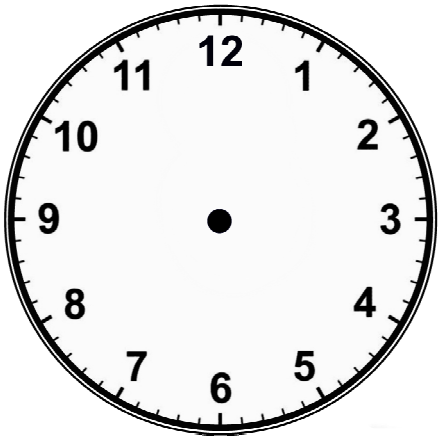	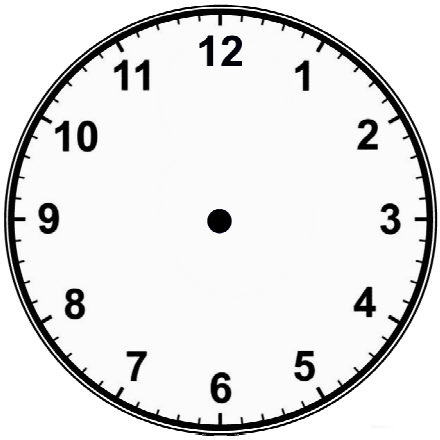
14:00	13:00	15:00
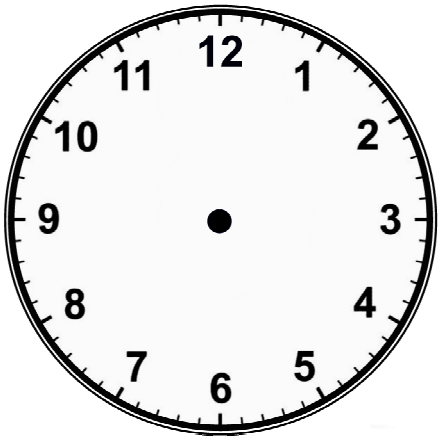	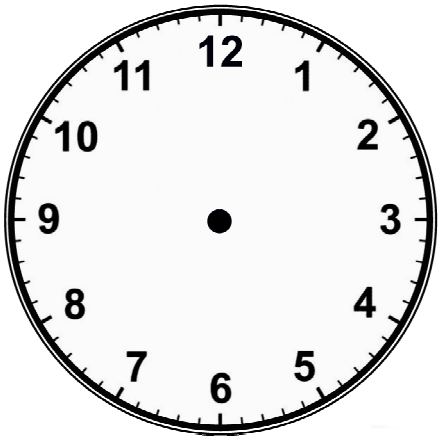	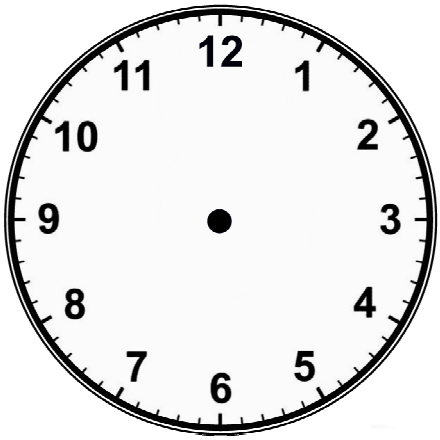
16:00	00:00	21:00

© www.snappymaths.com For non-commercial, educational use only.