O’clock – Draw the hands (24-hour digital) 4

Name: **Date:**

- Draw the missing hands on each clock.

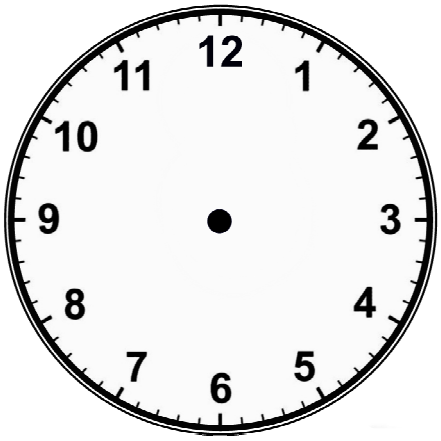	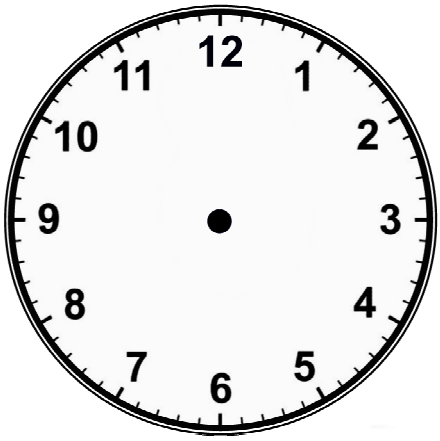	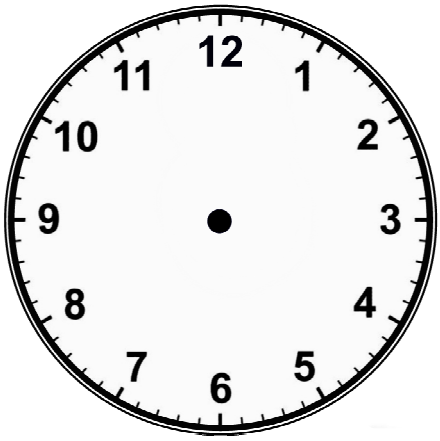
21:00	14:00	16:00
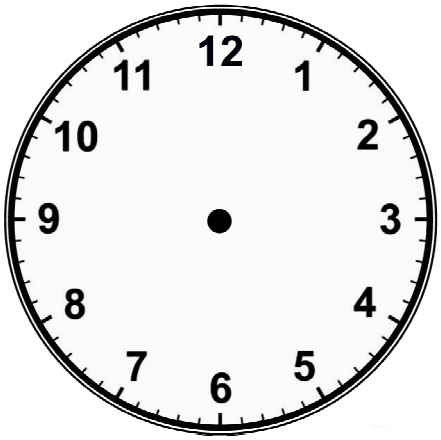	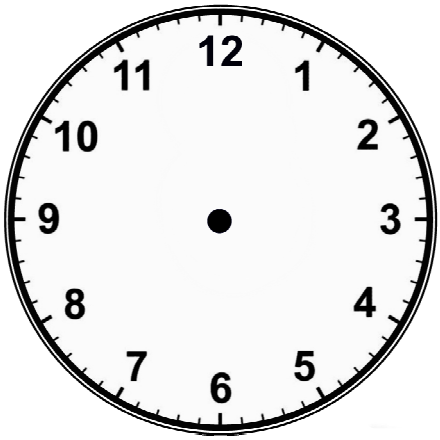	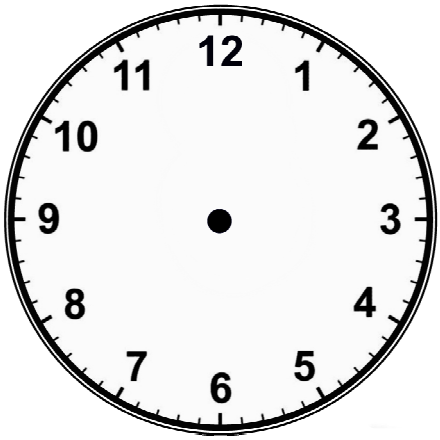
22:00	18:00	17:00
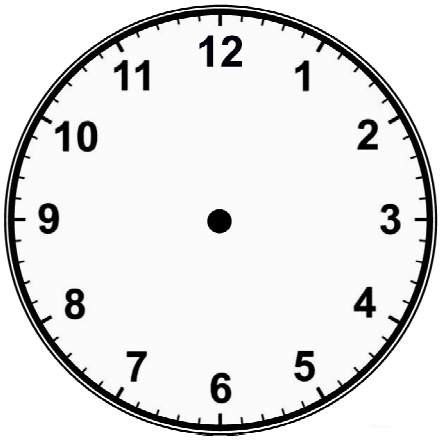	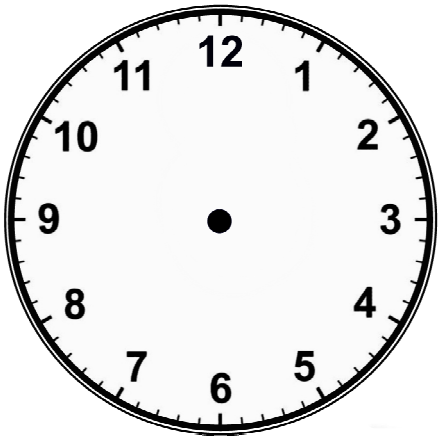	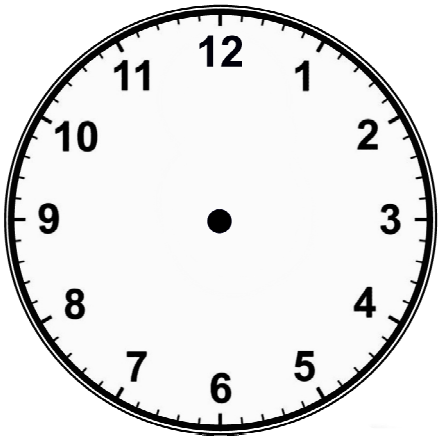
19:00	20:00	13:00

© www.snappymaths.com For non-commercial, educational use only.