O’clock – Draw the hands (24-hour digital) 5

Name: **Date:**

- Draw the missing hands on each clock.

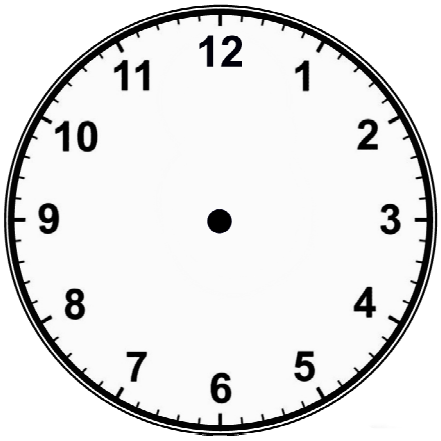	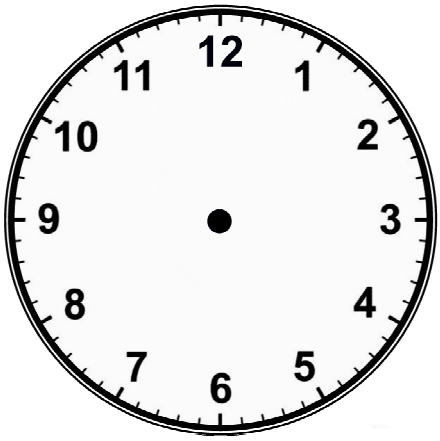	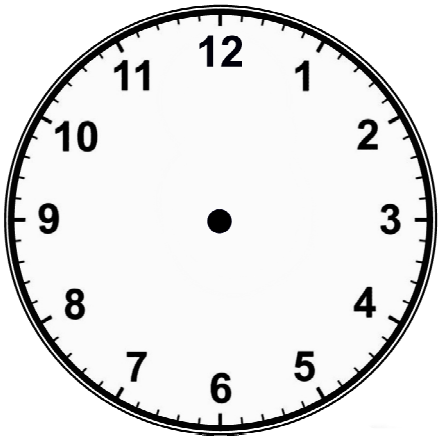
18:00	21:00	19:00
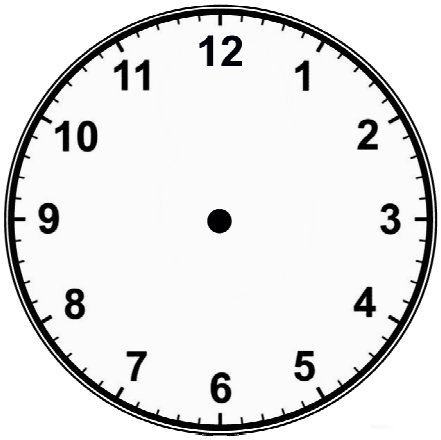	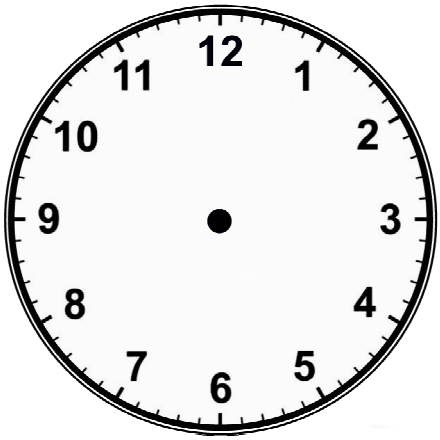	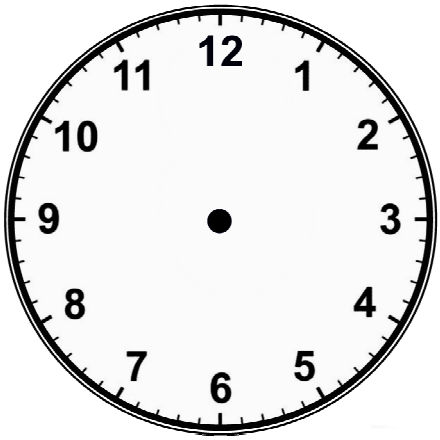
00:00	17:00	23:00
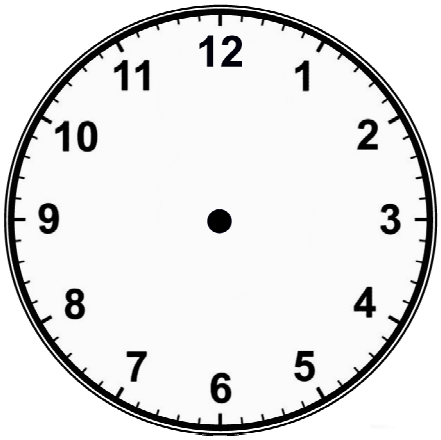	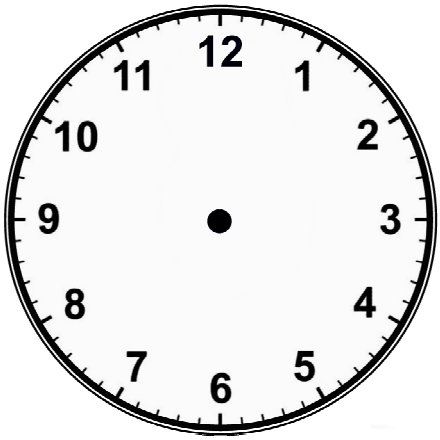	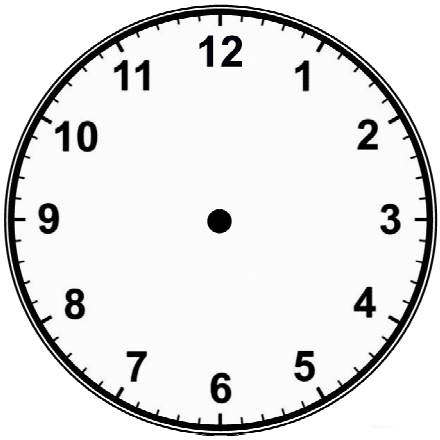
20:00	16:00	14:00

© www.snappymaths.com For non-commercial, educational use only.