O’clock – Draw the hands (words) 4

Name: **Date:**

- Draw the missing hands on each clock.

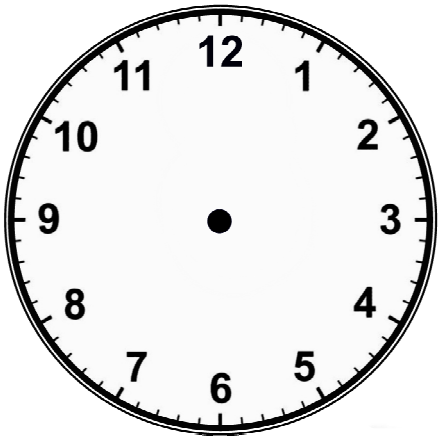	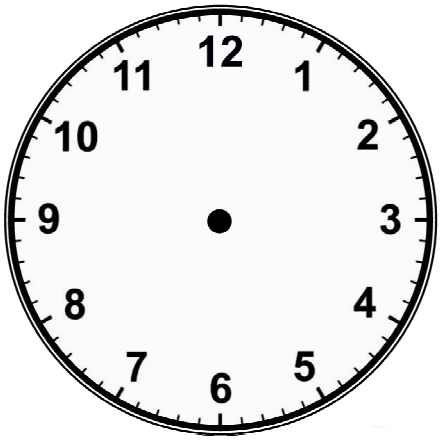	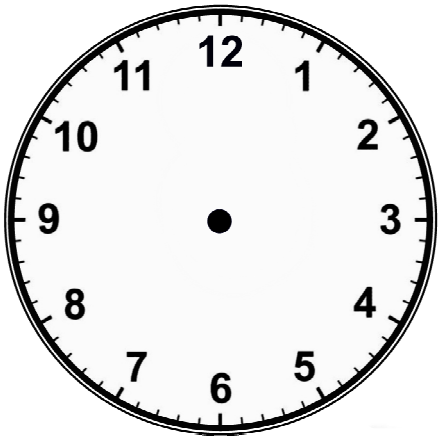
10 o’clock	5 o’clock	3 o’clock
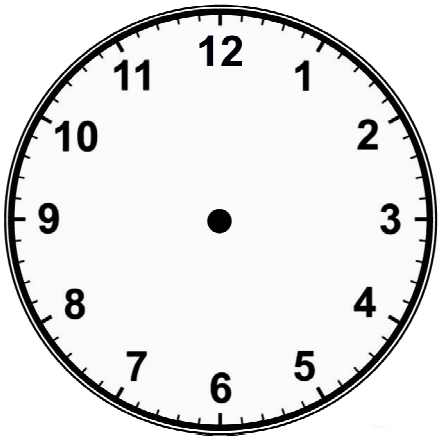	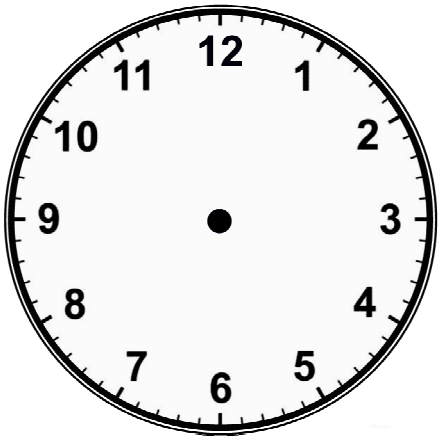	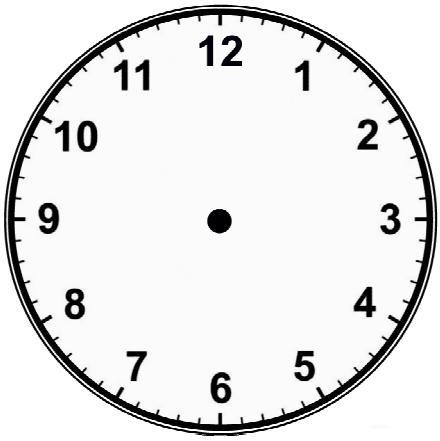
1 o’clock	4 o’clock	7 o’clock
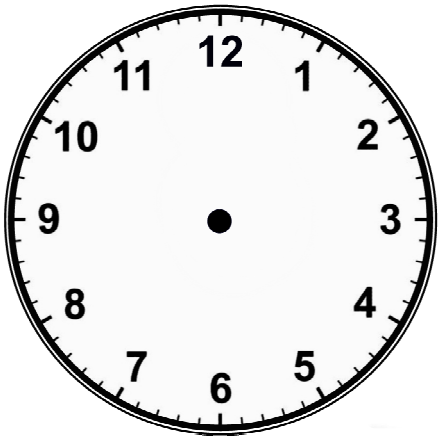	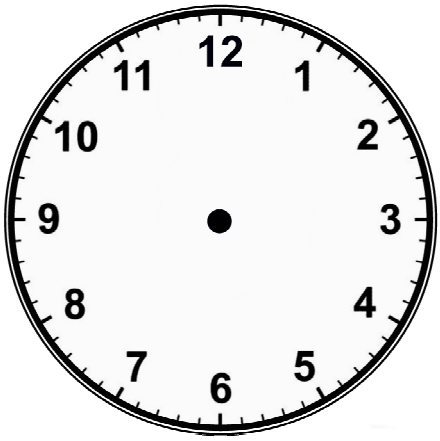	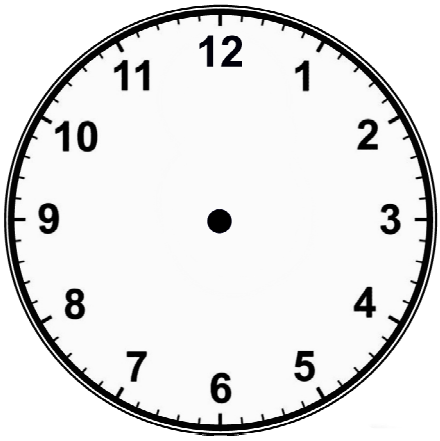
9 o’clock	11 o’clock	8 o’clock

© www.snappymaths.com For non-commercial, educational use only.