Name: Date:

Quarter Hours - Read Analogue, Write Digital (2)

♦ Write the time shown on each clock in digital format...

1.
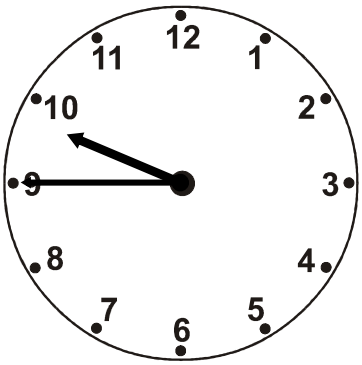

2.
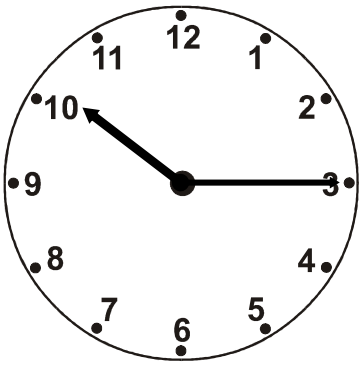

3.
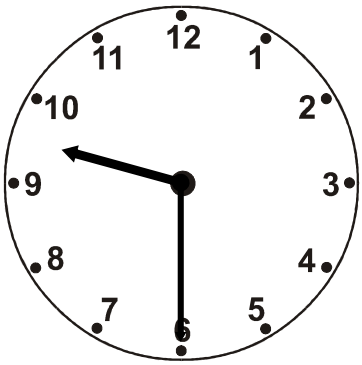

4.
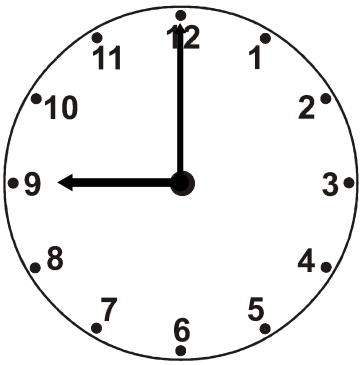

5.
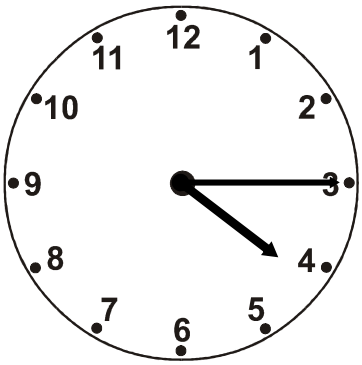

6.
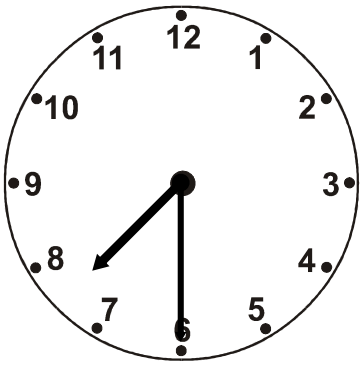

7.
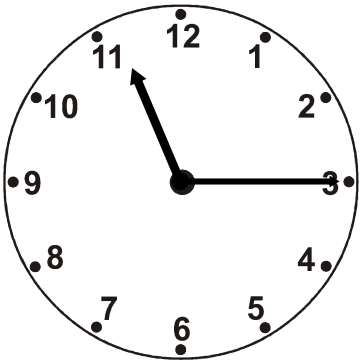

8.
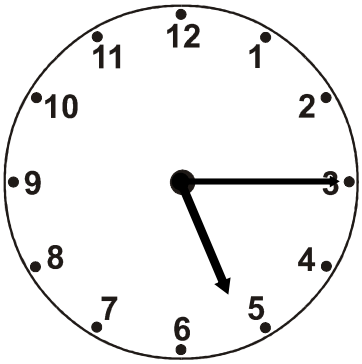

9.
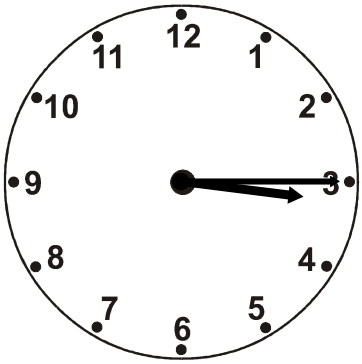

10.
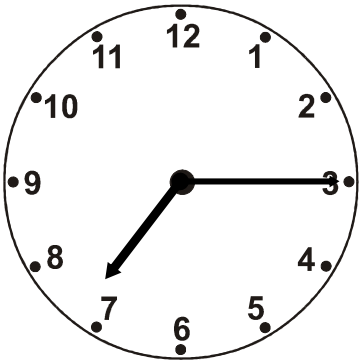

11.
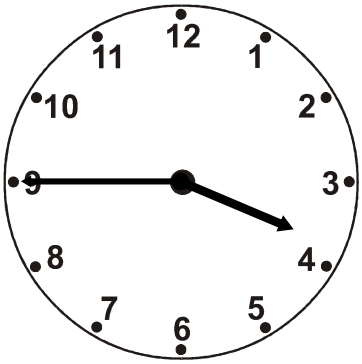

12.
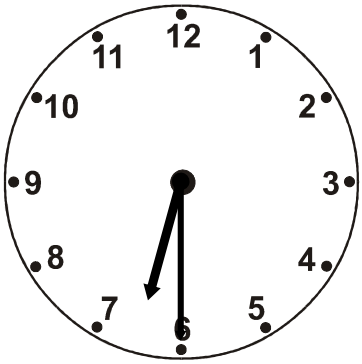

© www.snappymaths.com For non-commercial, educational use only.