Mad Maths Minutes

4x Table Representations

Write the 4x table equation represented in each way.

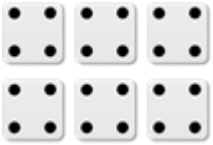

_____

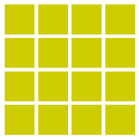

_____

?									
4	4	4	4	4	4	4	4	4	4

_____

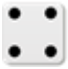

_____

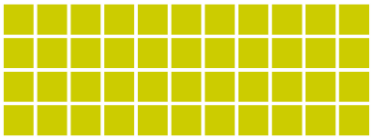

_____

?											
4	4	4	4	4	4	4	4	4	4	4	4

_____

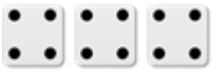

_____

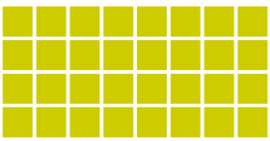

_____

?				
4	4	4	4	4

_____

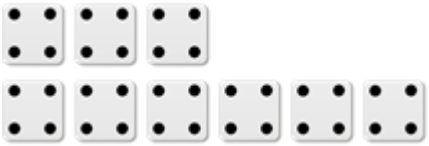

_____

Mad Maths Minutes

4x Table Representations

Write the 4x table equation represented in each way.

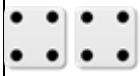

_____

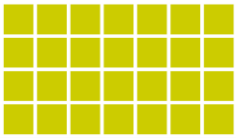

_____

?										
4	4	4	4	4	4	4	4	4	4	4

_____

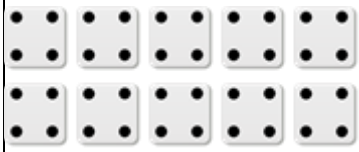

_____

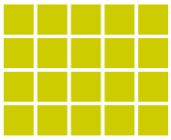

_____

?											
4	4	4	4	4	4	4	4	4	4	4	4

_____

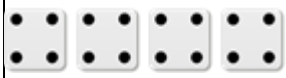

_____

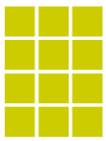

_____

?					
4	4	4	4	4	4

_____

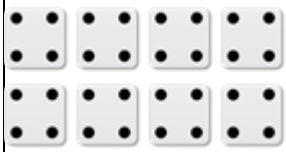

_____

www.snappymaths.com

Mad Maths Minutes

4x Table Representations

Write the 4x table equation represented in each way.

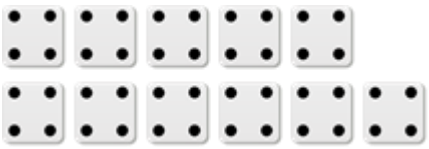

_____

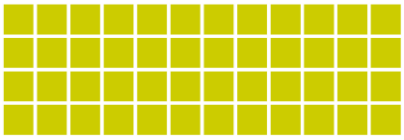

_____

?					
4	4	4	4	4	4

_____

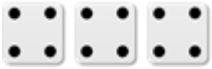

_____

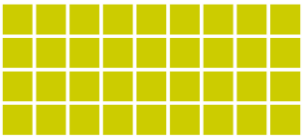

_____

?				
4	4	4	4	4

_____

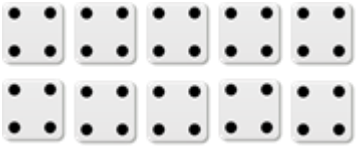

_____

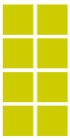

_____

?			
4	4	4	4

_____

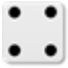

_____

Mad Maths Minutes

4x Table Representations

Write the 4x table equation represented in each way.

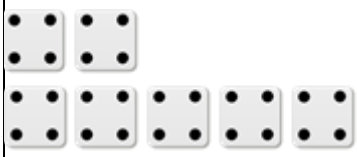

_____

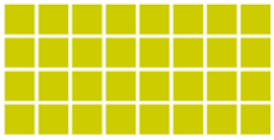

_____

?	
4	4

_____

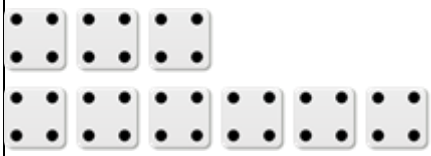

_____

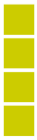

_____

?										
4	4	4	4	4	4	4	4	4	4	4

_____

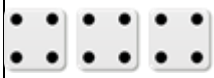

_____

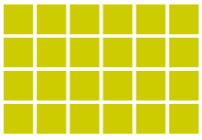

_____

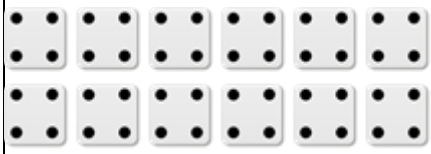

?									
4	4	4	4	4	4	4	4	4	4

_____

_____

www.snappymaths.com