Finding Half of a Shape

Name: **Date:**

A half is one of two **equal** parts. **Two halves** make up **one whole**.

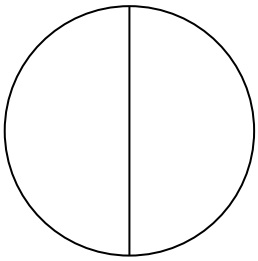

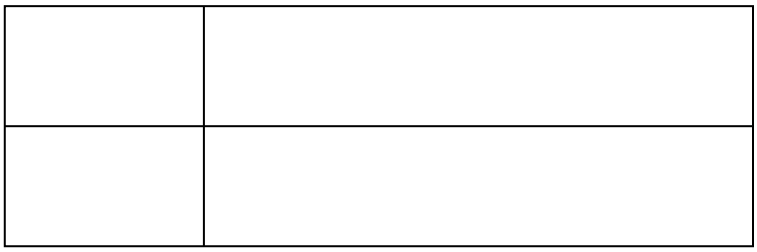

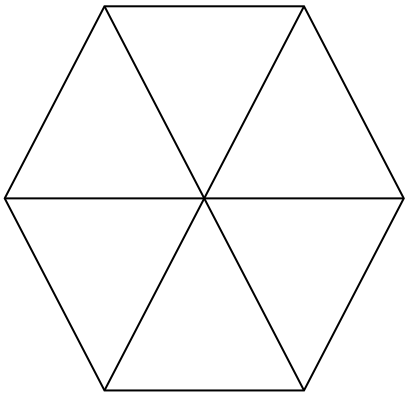

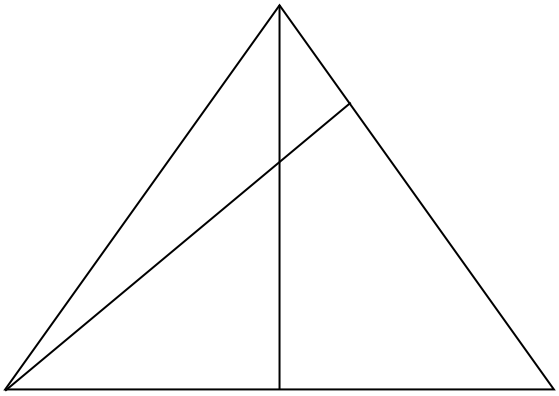

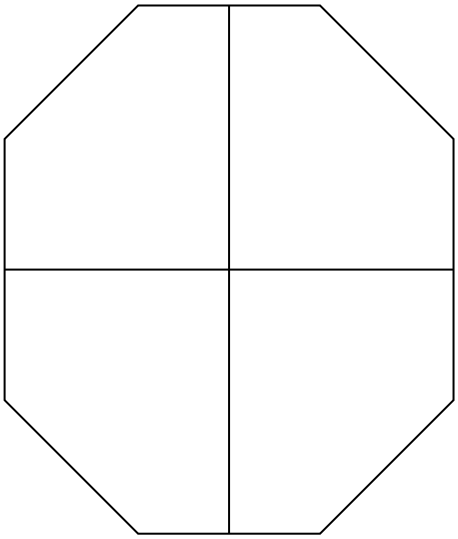

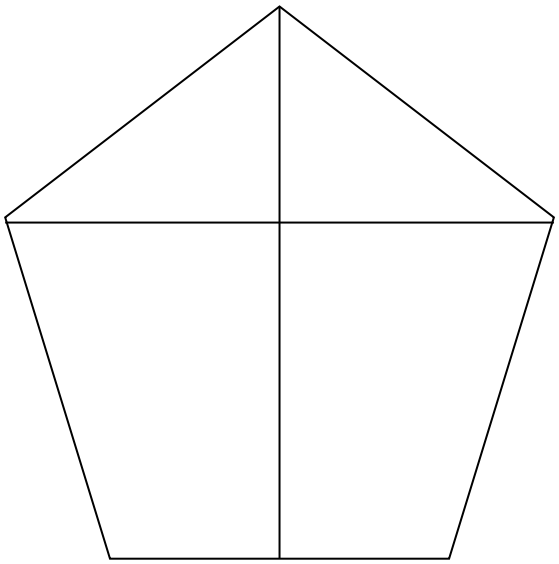

- Colour 'half' of each shape.

LO: To show my understanding of 'half' by finding half of a given shape.				

© www.snappymaths.com For non-commercial, educational use only.