Finding Quarter of a Grid Sheet 2

Name: **Date:**

A quarter is one of four **equal** parts. Four quarters make up one whole.

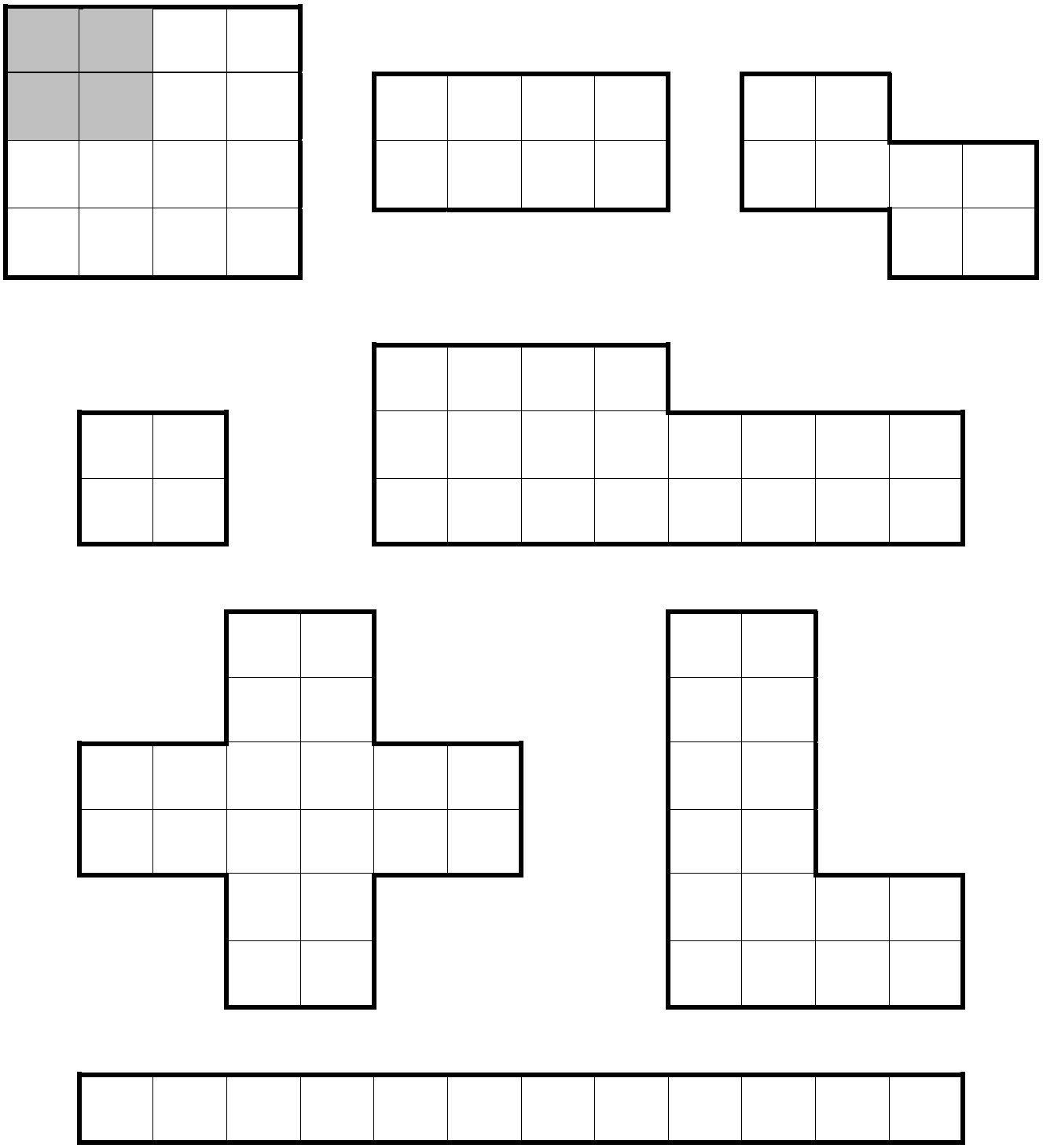

- Colour one quarter of each grid.

LO: To show my understanding of 'quarter' by shading a quarter of each grid.			

© www.snappymaths.com For non-commercial, educational use only.